BISHOP PUZZLES
KNIGHT PUZZLES
QUEEN PUZZLES
ANSWERS

PAWN MOWER

INSTRUCTIONS

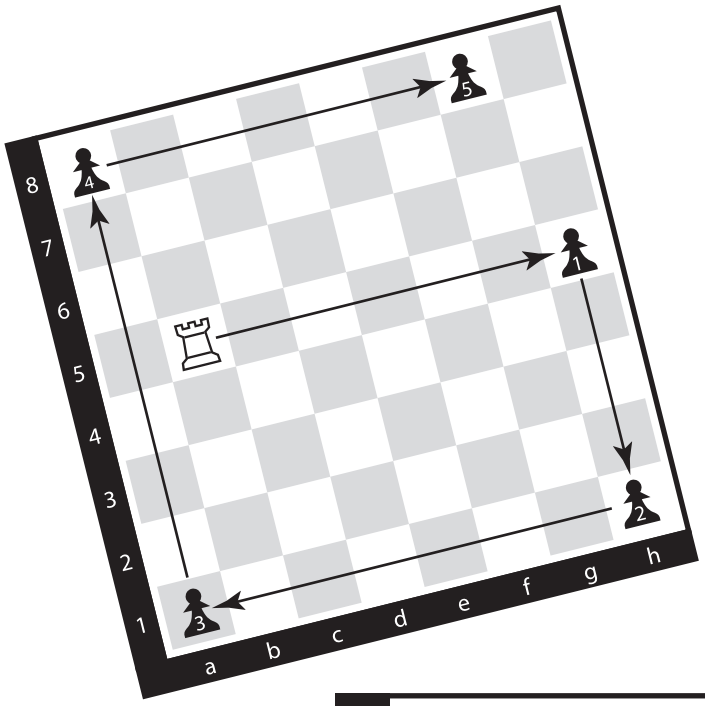

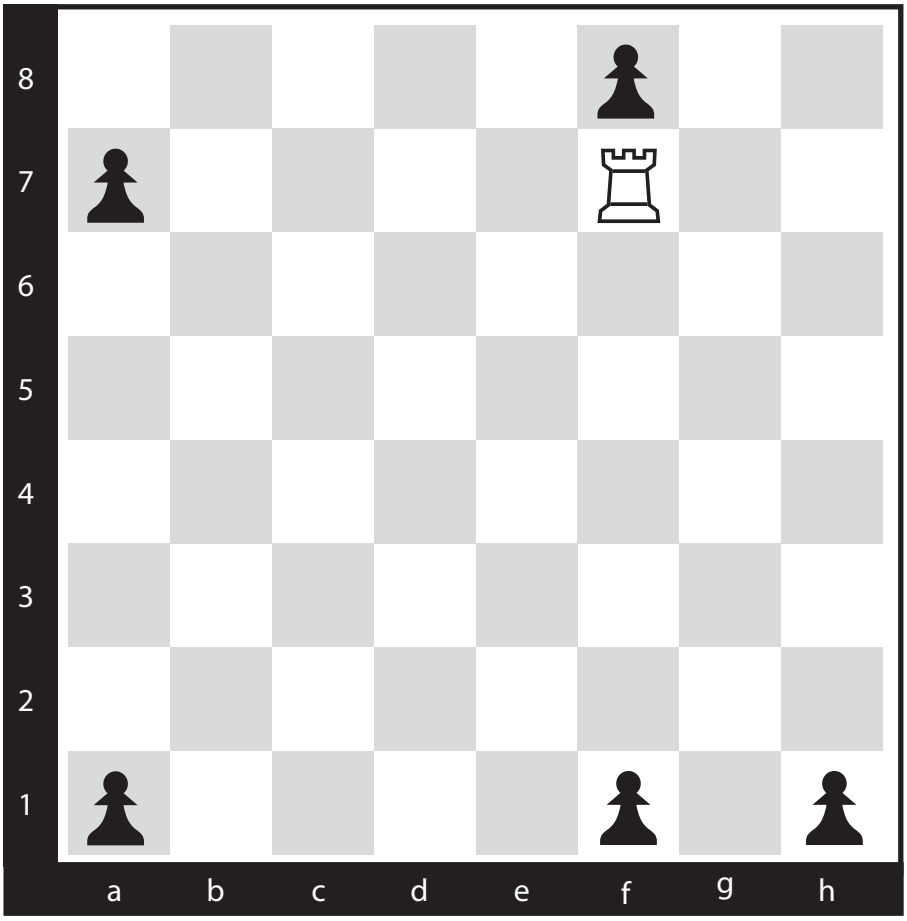

Use the rook to eliminate all the pawns on the board. A rook moves vertically and horizontally. It can get rid of all five pawns by moving right, then down, then left, then up, and, finally, right. Five pawns, five moves. An efficient way to describe this is by writing the moves out like this:

h5 h1 a1 a8 g8

♖5

SAMPLE PUZZLES

1. _____ _____ _____ _____ _____

Pawn Mower ♦ Volume 2 Samples
© 2010 Ashley Parr, LLC

♖5

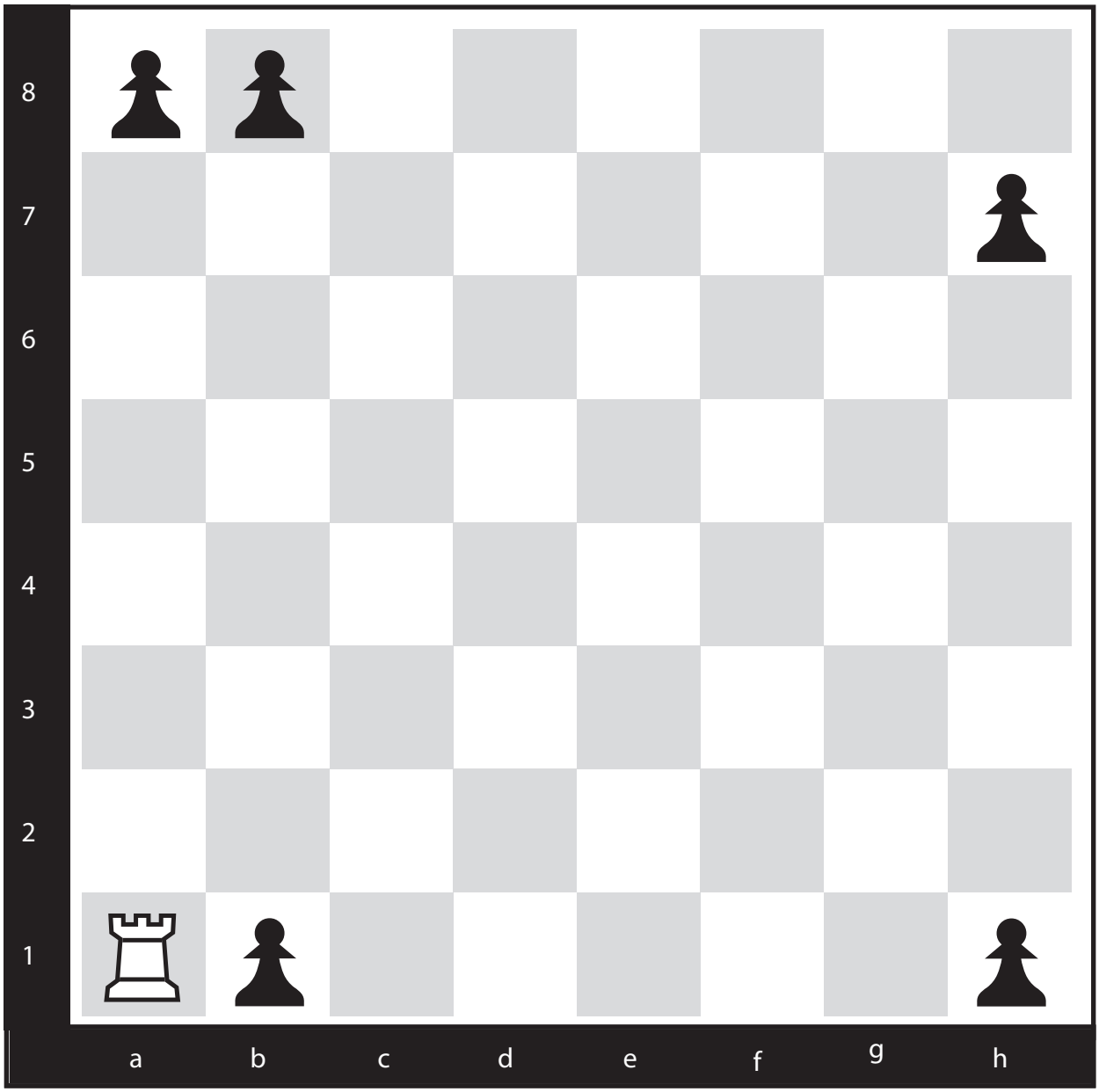

2. _____ _____ _____ _____ _____

© 2010 Ashley Parr, LLC

♖6

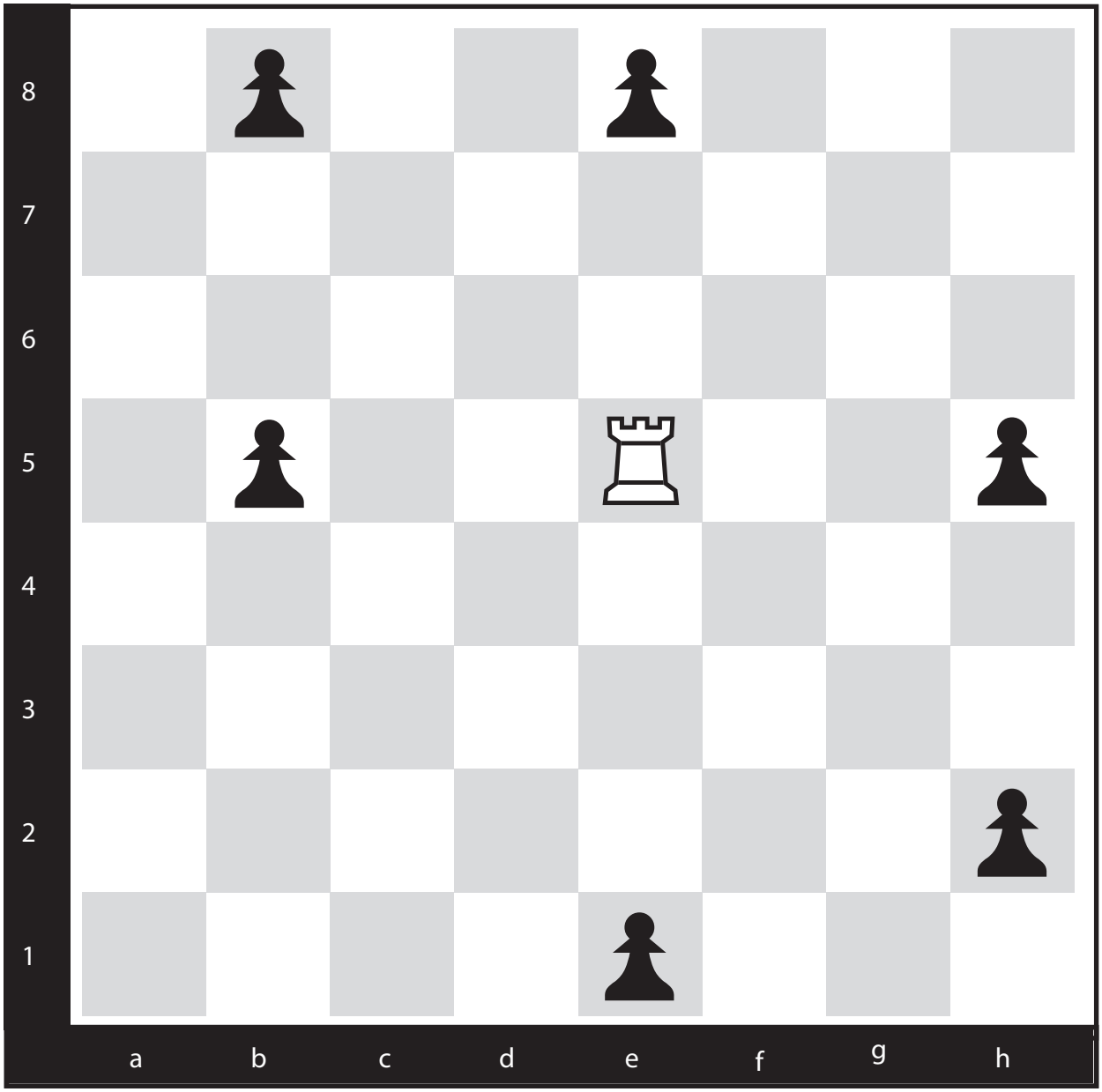

3. _____ _____ _____ _____ _____ _____

© 2010 Ashley Parr, LLC

♖6

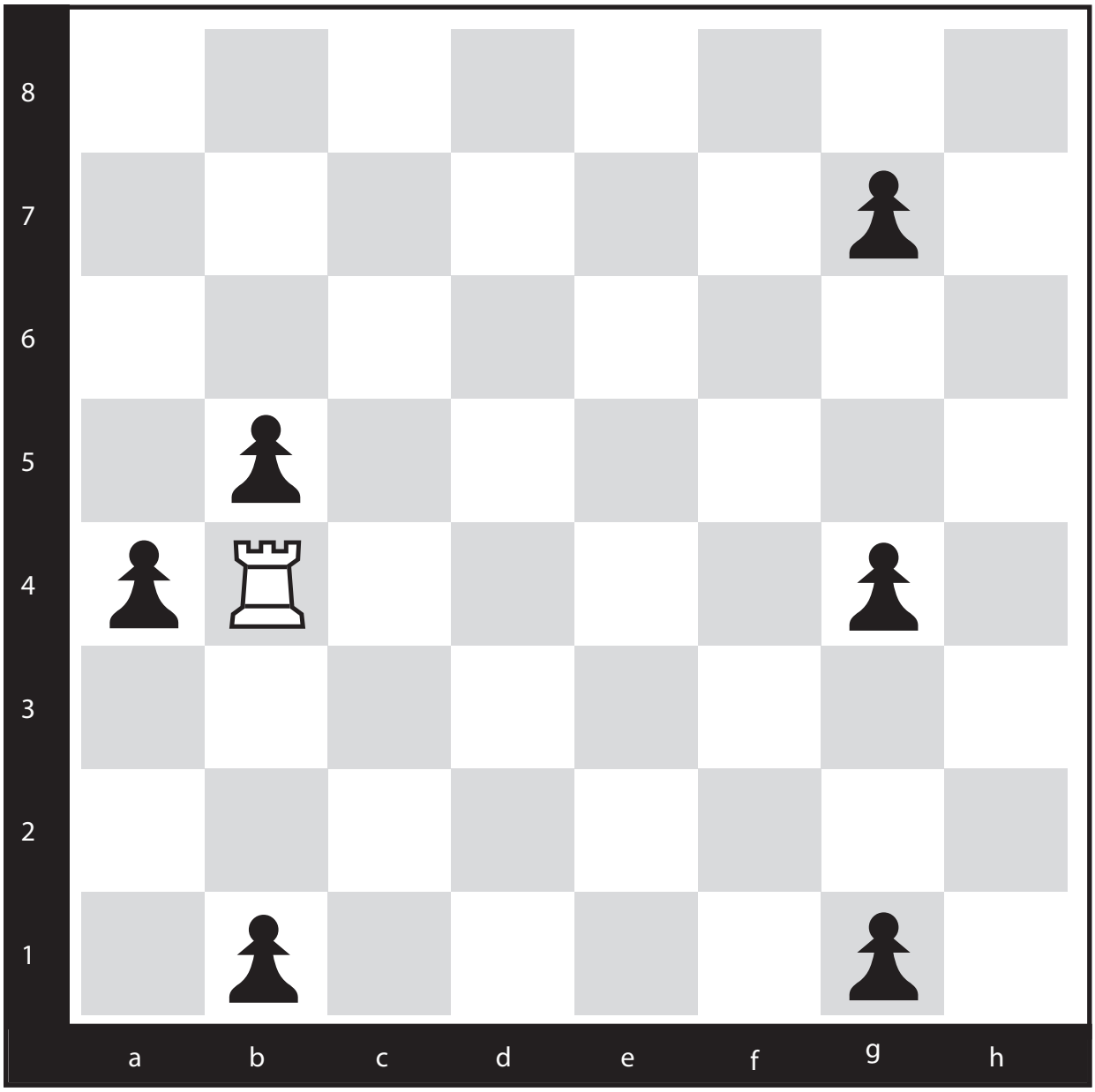

4. _____ _____ _____ _____ _____ _____

© 2010 Ashley Parr, LLC

♖7

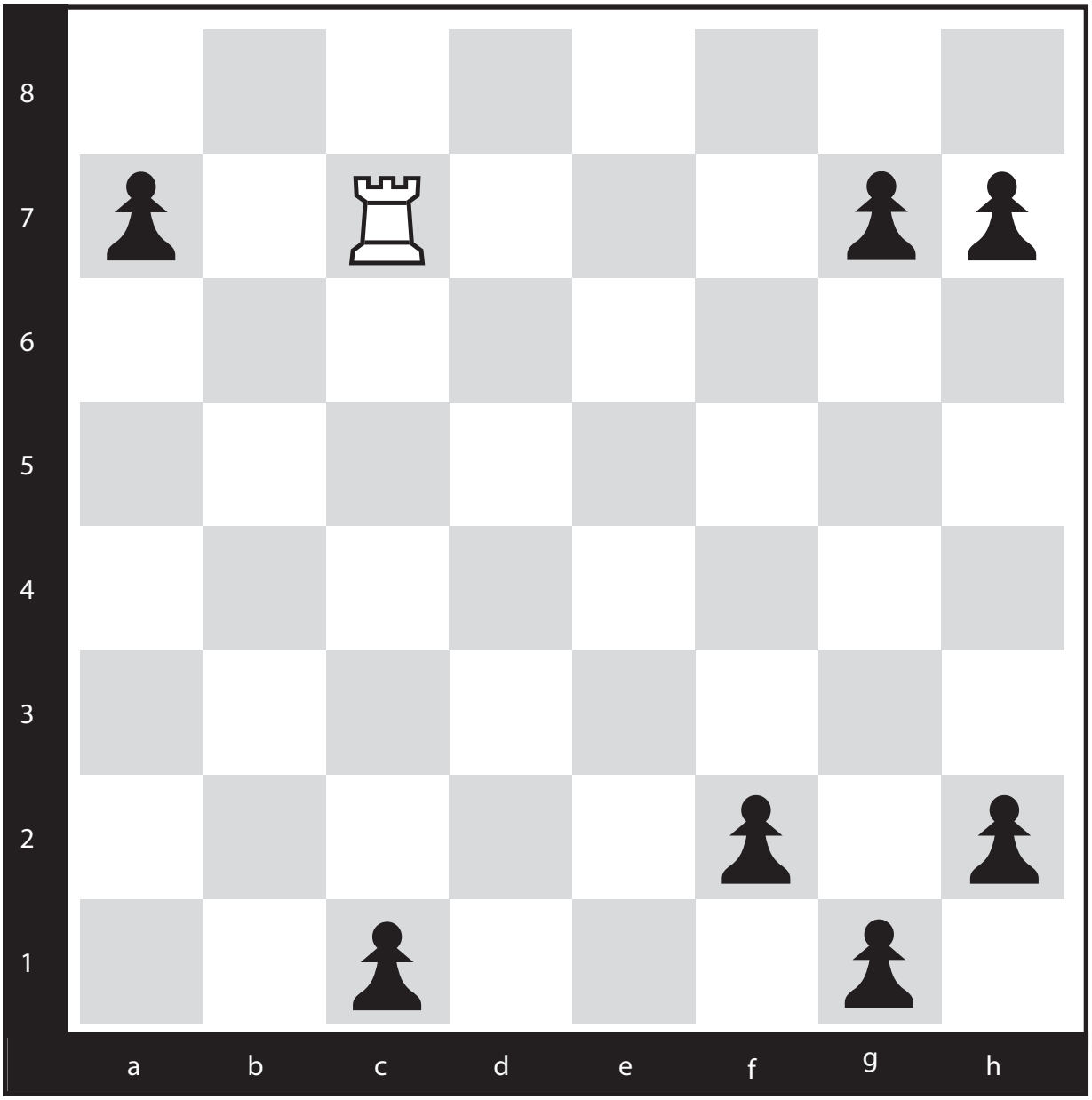

5. _____ _____ _____ _____ _____ _____

_____

© 2010 Ashley Parr, LLC

♖9

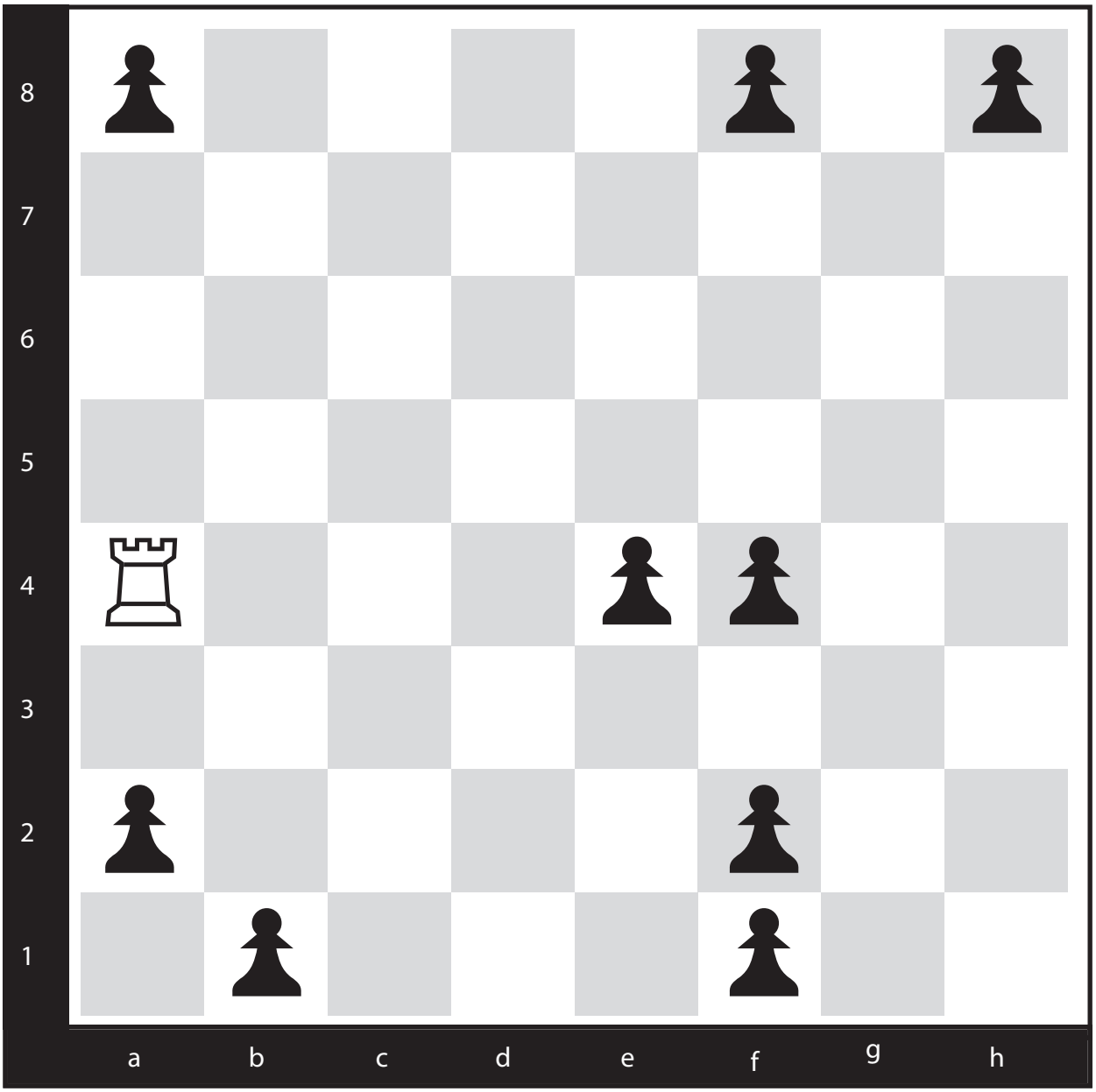

6. _____ _____ _____ _____ _____

_____ _____ _____ _____

© 2010 Ashley Parr, LLC

♖9

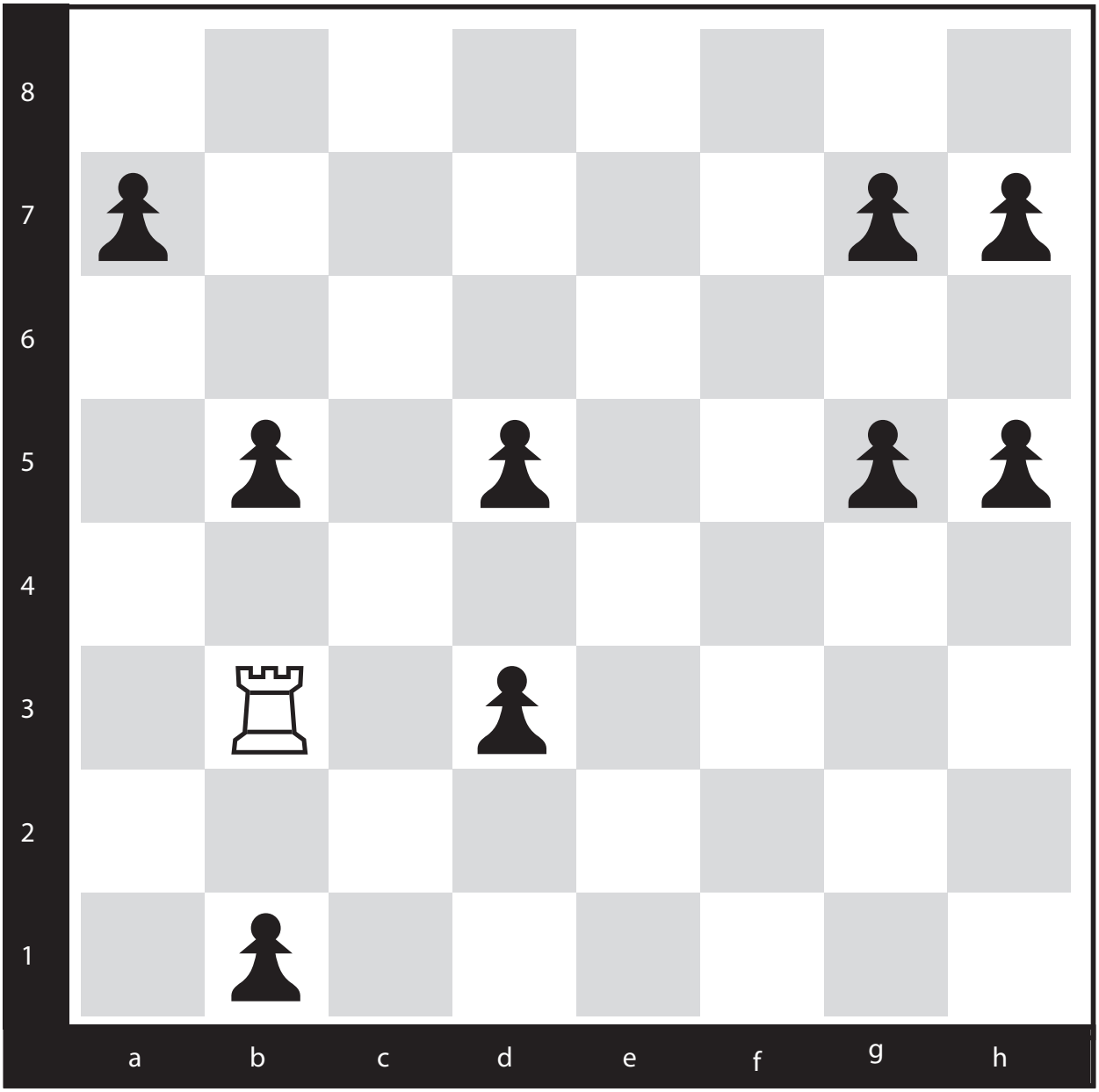

7. _____ _____ _____ _____ _____

_____ _____ _____ _____

© 2010 Ashley Parr, LLC

♖10

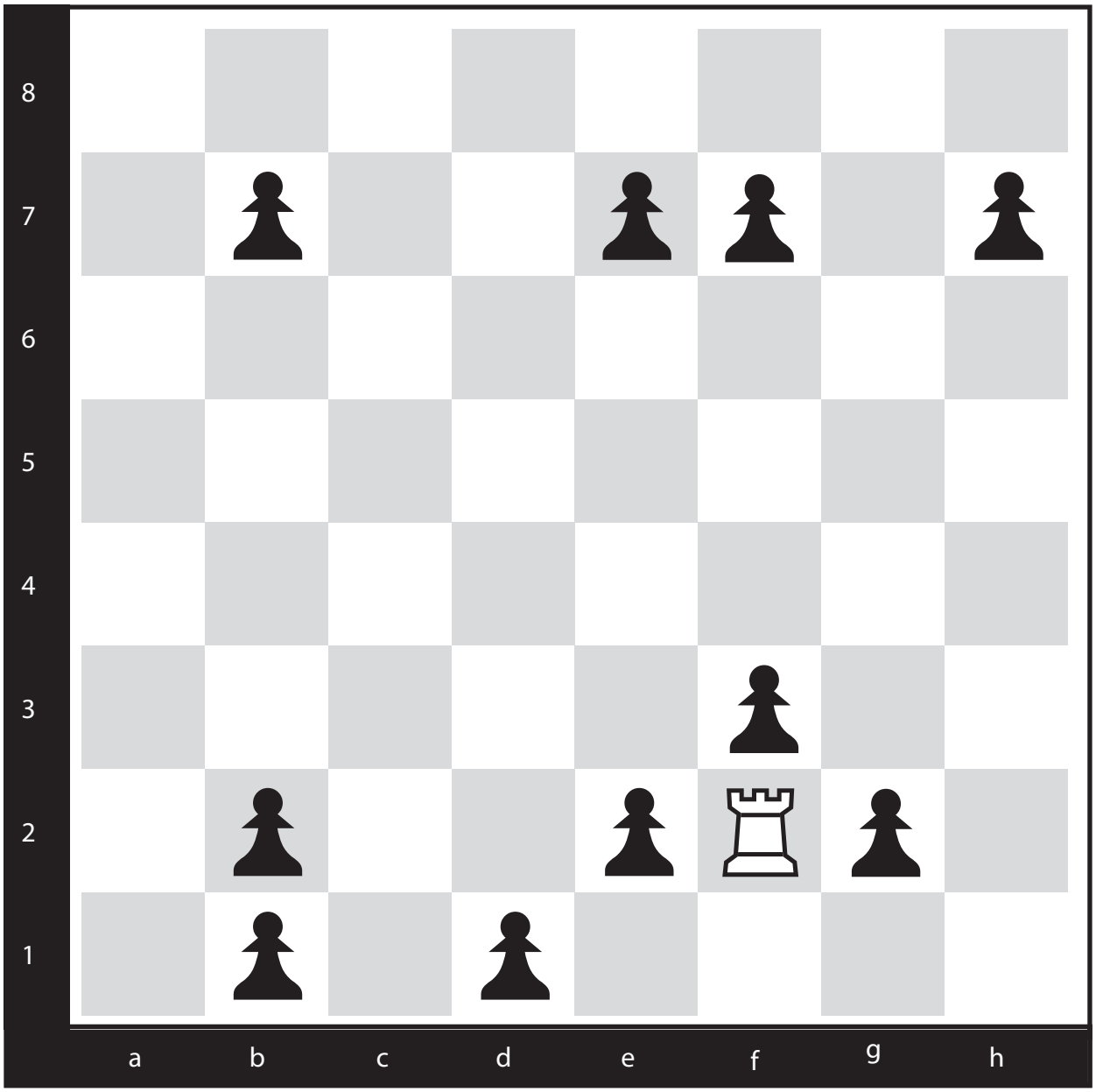

8. _____ _____ _____ _____ _____

_____ _____ _____ _____ _____

© 2010 Ashley Parr, LLC

♖18

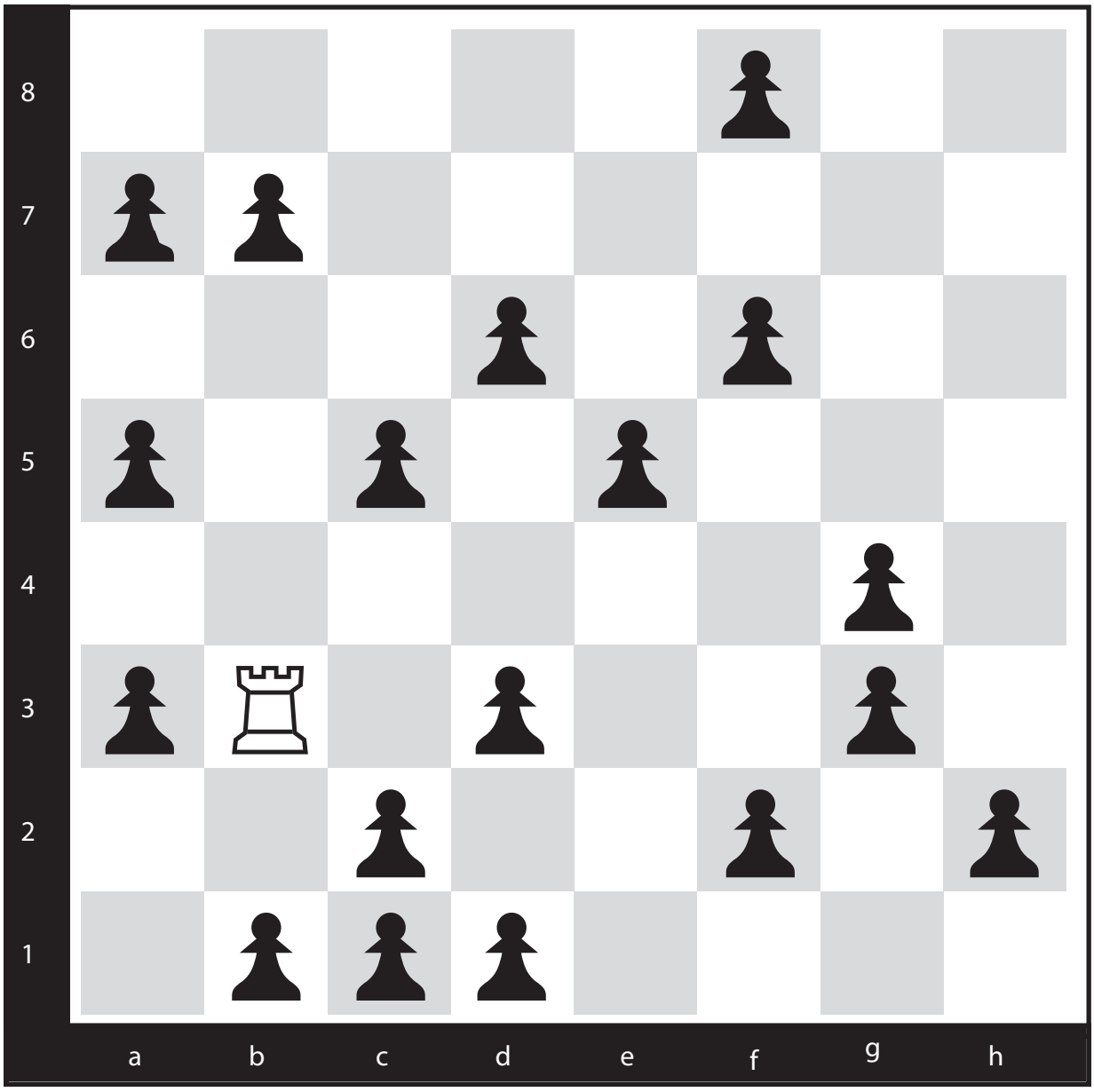

9. _____ _____ _____ _____ _____ _____

_____ _____ _____ _____ _____ _____

_____ _____ _____ _____ _____ _____

© 2010 Ashley Parr, LLC

ANSWERS FOR ROOK PUZZLES

1. f8, f1, h1, a1, a7

2. a8, b8, b1, h1, h7

3. e1, e8, b8, b5, h5, h2

4. a4, g4, g7, g1, b1, b5

5. c1, g1, g7, a7, h7, h2, f2

6. e4, f4, f8, h8, a8, a2, f2, f1, b1

7. d3, d5, g5, g7, a7, h7, h5, b5, b1

8. f3, f7, h7, e7, e2, g2, b2, b7, b1, d1

9. b7, b1, c1, d1, d3, d6, f6, f8, f2, h2, c2, c5, e5, a5, a7, a3, g3, g4

© 2010 Ashley Parr, LLC

PAWN MOWER

BISHOP INSTRUCTIONS

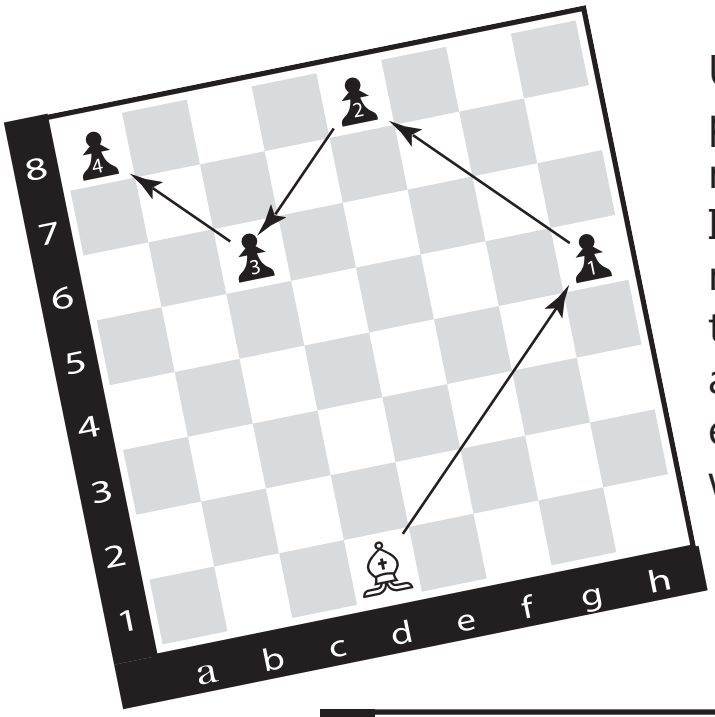

Use the bishop to eliminate all the pawns on the board. A bishop moves diagonally, in any direction. It can get rid of all four pawns by moving diagonally up and right, then down and left, and, finally, up and left. Four pawns, moves. An efficient way to describe this is by writing the moves out like this:

h5 e8 c6 a8

5

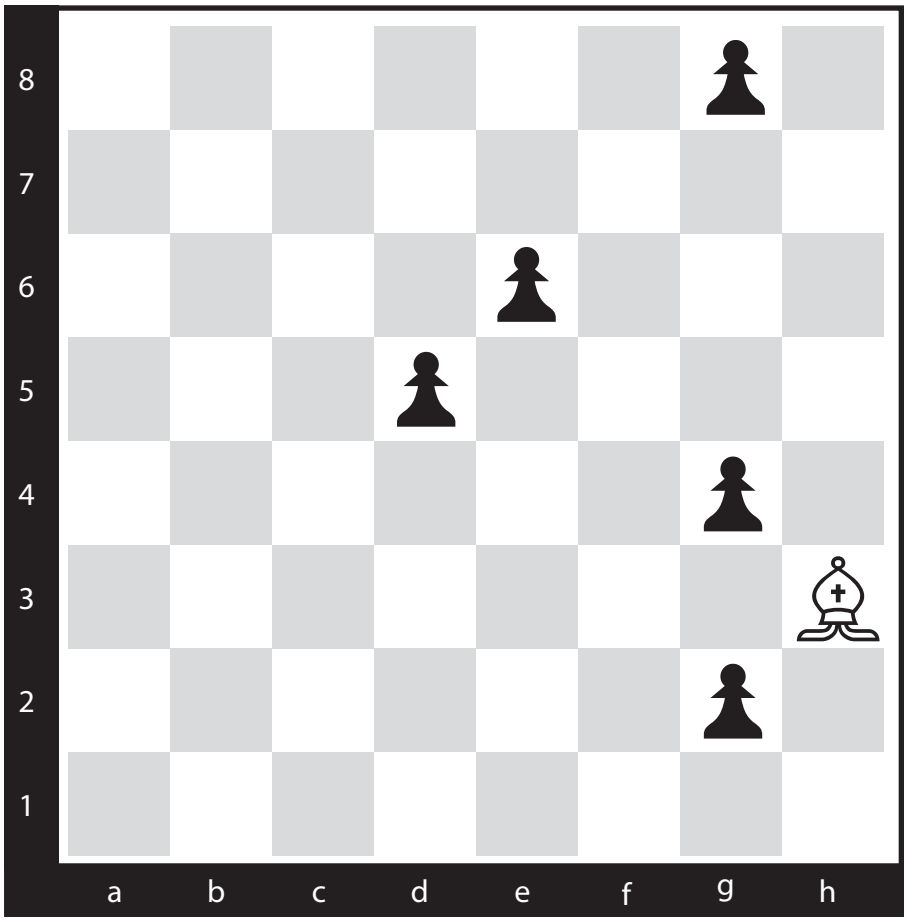

SAMPLE PUZZLES

1. _____ _____ _____ _____ _____

© 2010 Ashley Parr, LLC

5

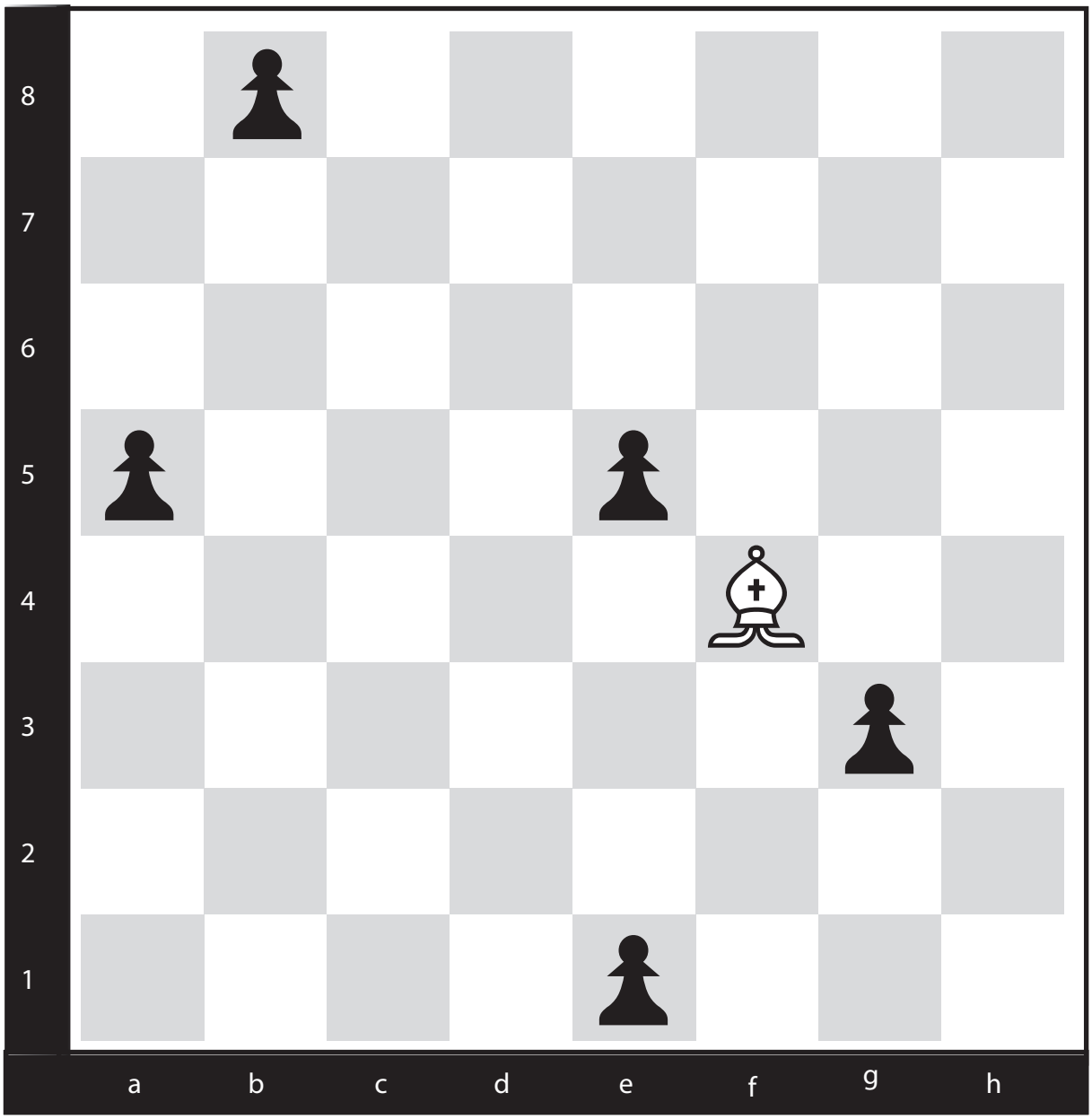

2. _____ _____ _____ _____ _____

© 2010 Ashley Parr, LLC

6

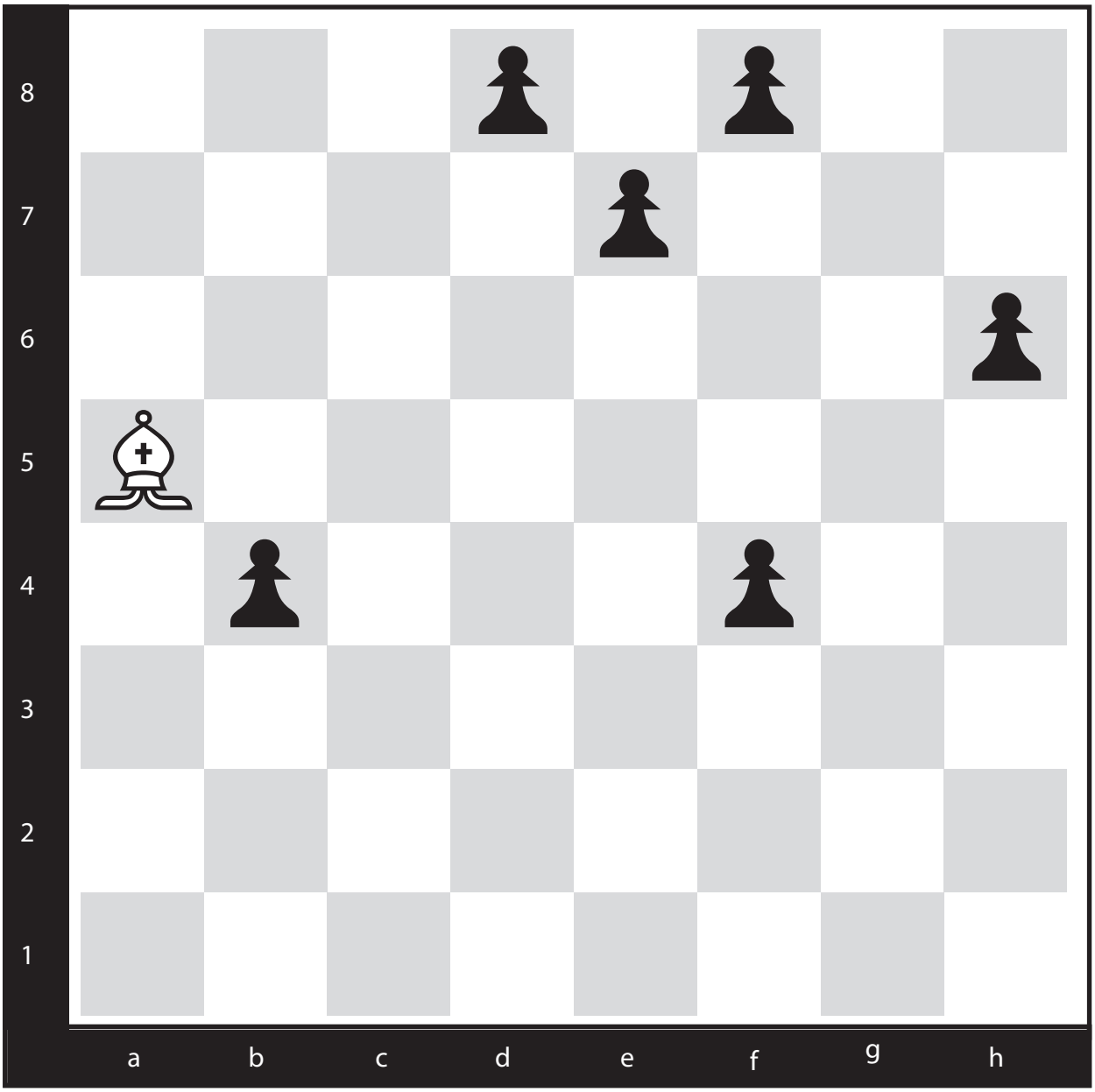

3. _____ _____ _____ _____ _____ _____

© 2010 Ashley Parr, LLC

6

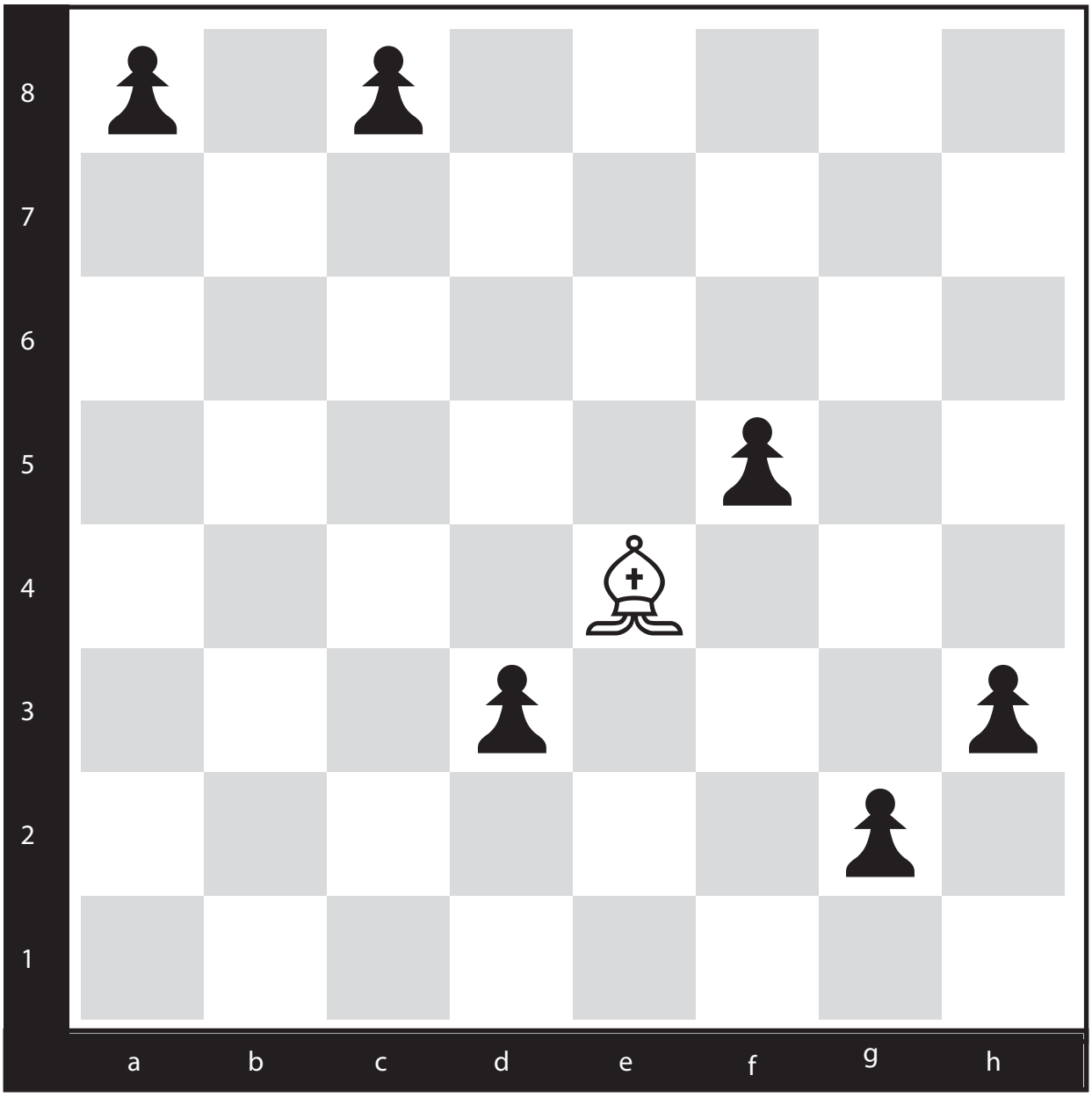

4. _____ _____ _____ _____ _____ _____

© 2010 Ashley Parr, LLC

7

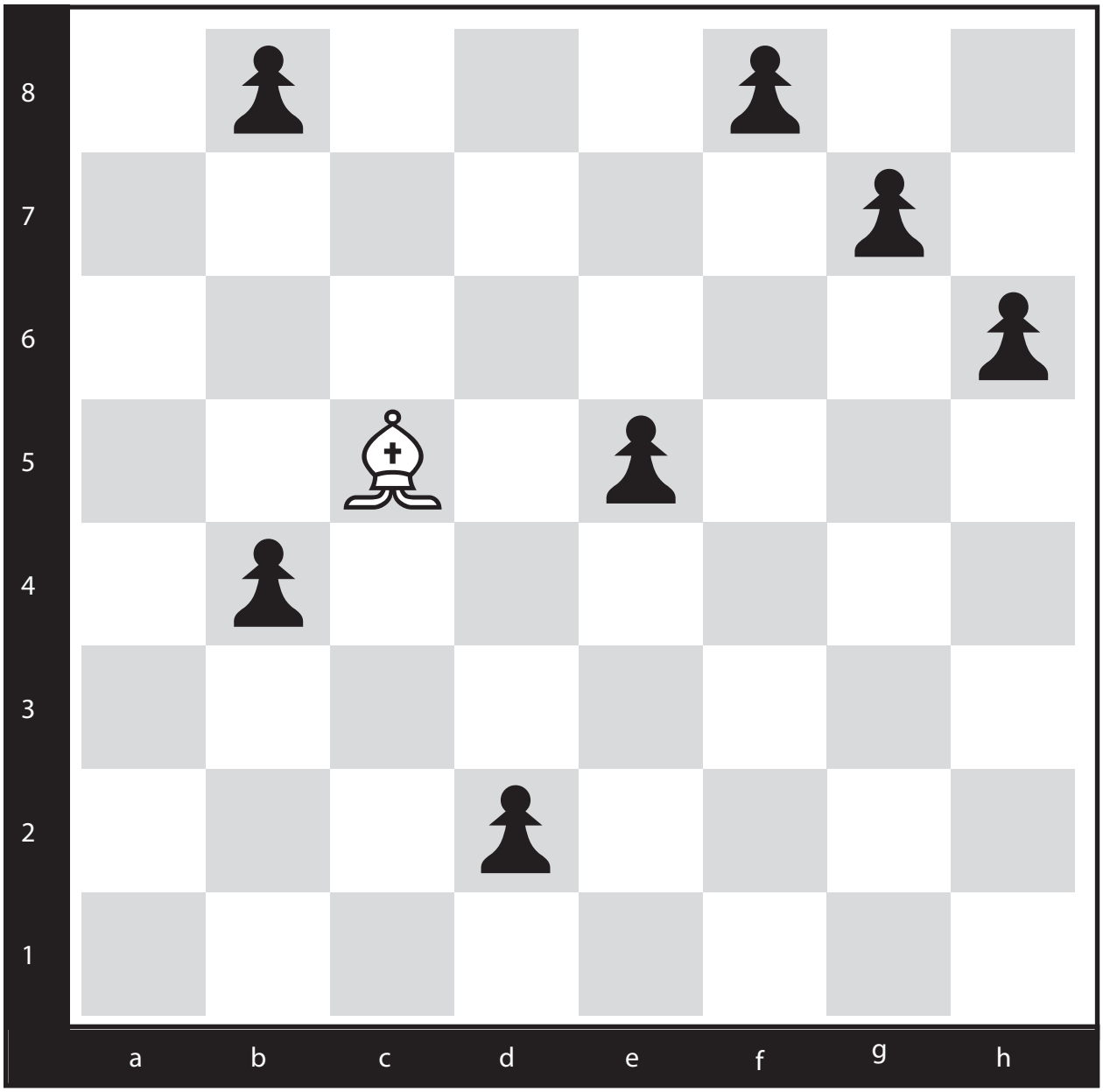

5. _____ _____ _____ _____ _____ _____

_____

© 2010 Ashley Parr, LLC

9

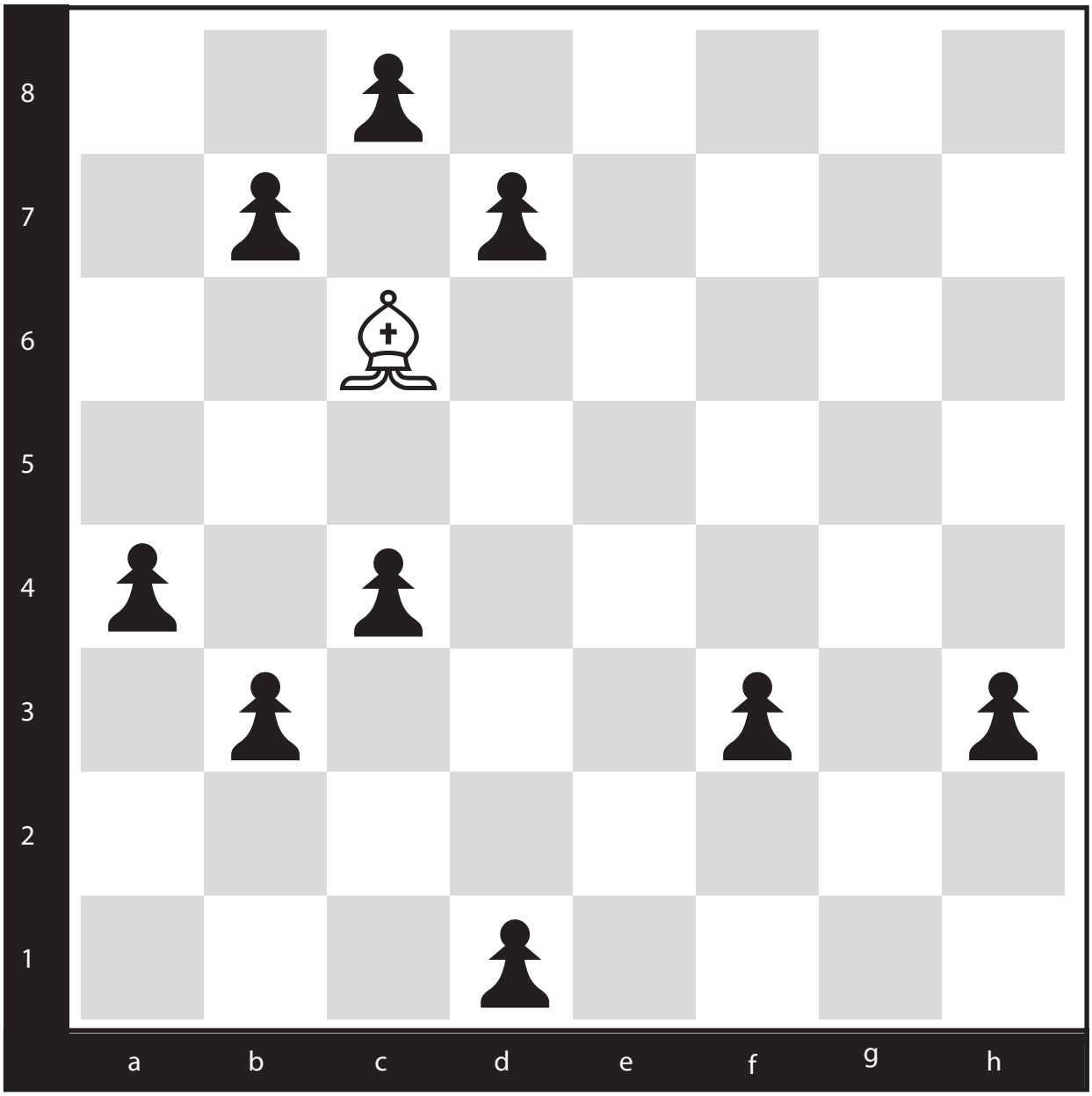

6. _____ _____ _____ _____ _____

_____ _____ _____ _____

© 2010 Ashley Parr, LLC

9

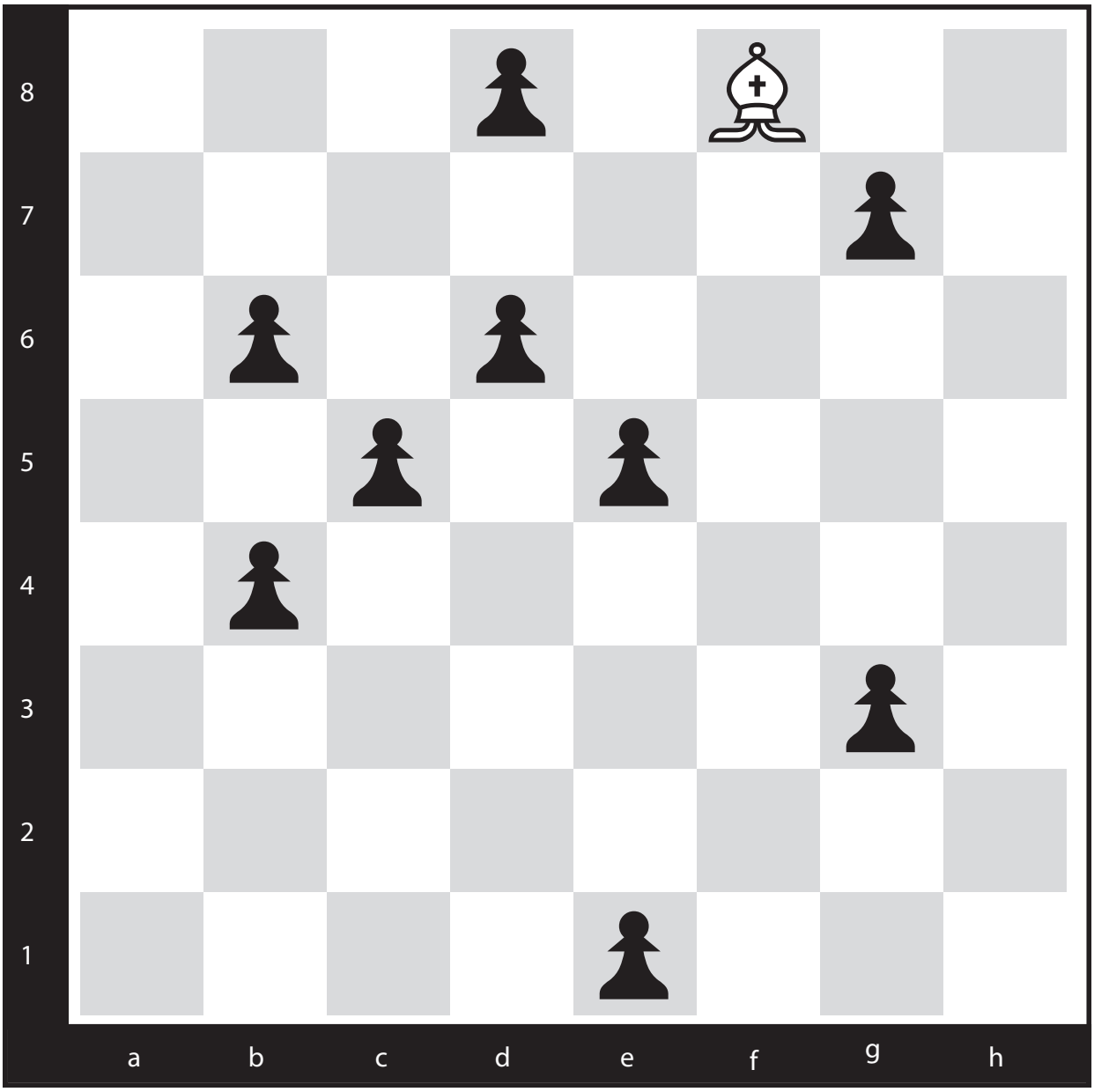

7. _____ _____ _____ _____ _____

_____ _____ _____ _____

© 2010 Ashley Parr, LLC

10

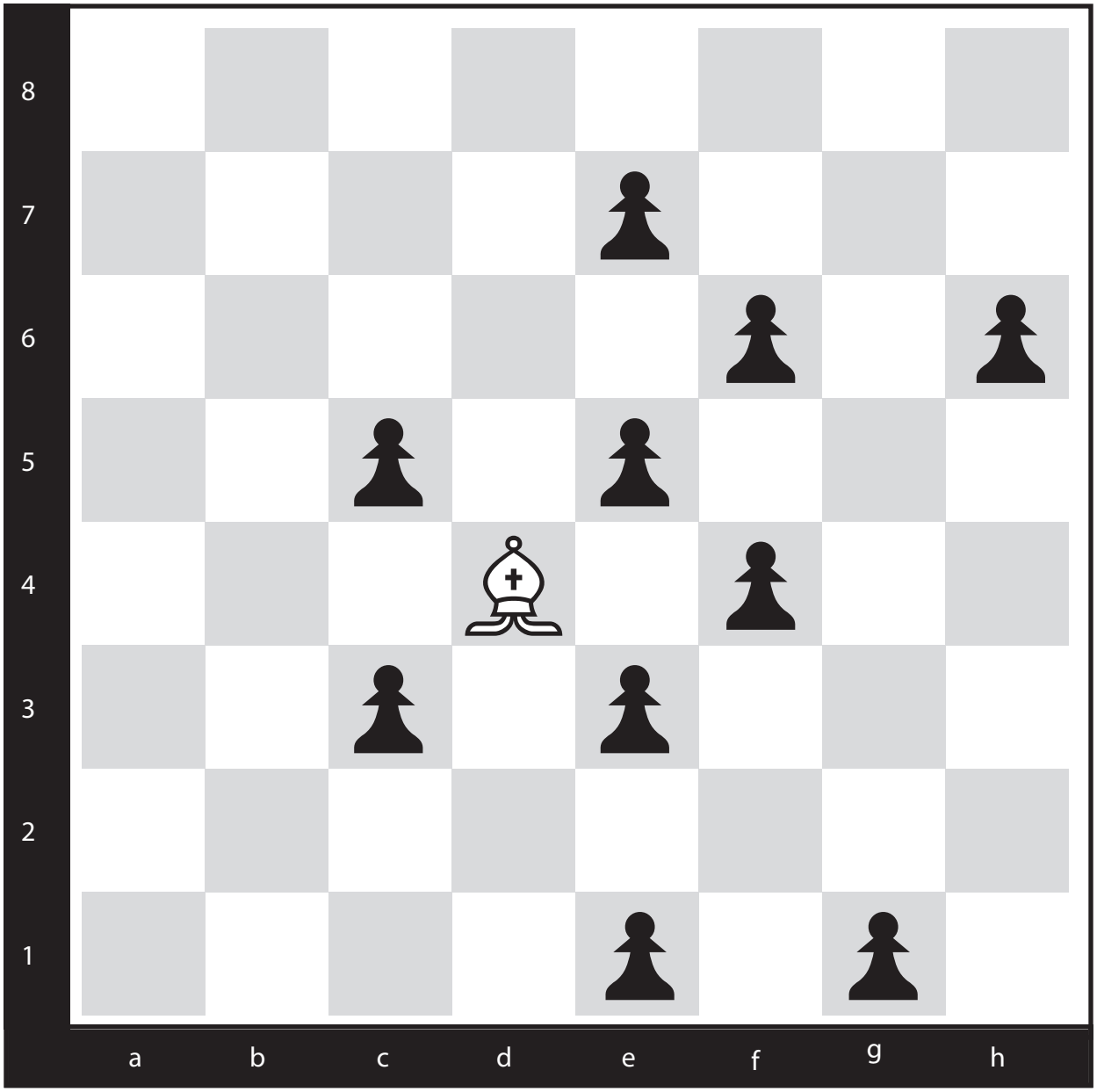

8. _____ _____ _____ _____ _____

_____ _____ _____ _____ _____

© 2010 Ashley Parr, LLC

15

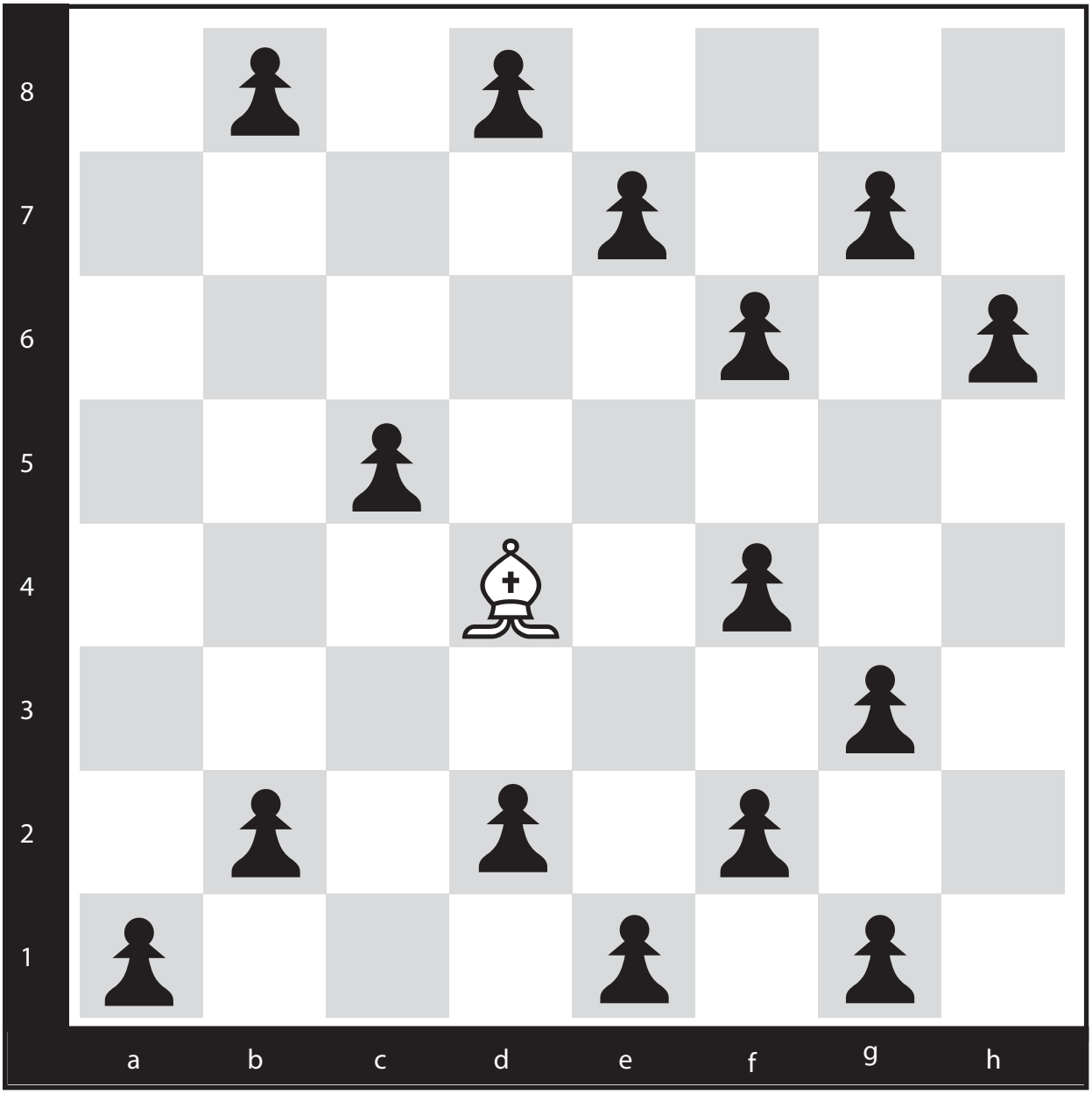

9. _____ _____ _____ _____ _____ _____

_____ _____ _____ _____ _____ _____

_____ _____ _____

© 2010 Ashley Parr, LLC

ANSWERS FOR BISHOP PUZZLES

1. g4, e6, g8, d5, g2

2. e5, b8, g3, e1, a5

3. d8, e7, b4, f8, h6, f4

4. d3, f5, c8, h3, g2, a8

5. f8, b4, d2, h6, g7, e5, b8

6. a4, d7, h3, c8, b7, f3, d1, b3, c4

7. g7, e5, d6, g3, e1, b4, c5, b6, d8

8. e5, f4, h6, e3, g1, c5, e7, f6, c3, e1

9. f2, g1, c5, e7, d8, f6, b2, a1, g7, h6, f4, b8, g3, e1, d2

© 2010 Ashley Parr, LLC

ROOK PUZZLES
BISHOP PUZZLES
QUEEN PUZZLES
ANSWERS

PAWN MOWER

KNIGHT INSTRUCTIONS

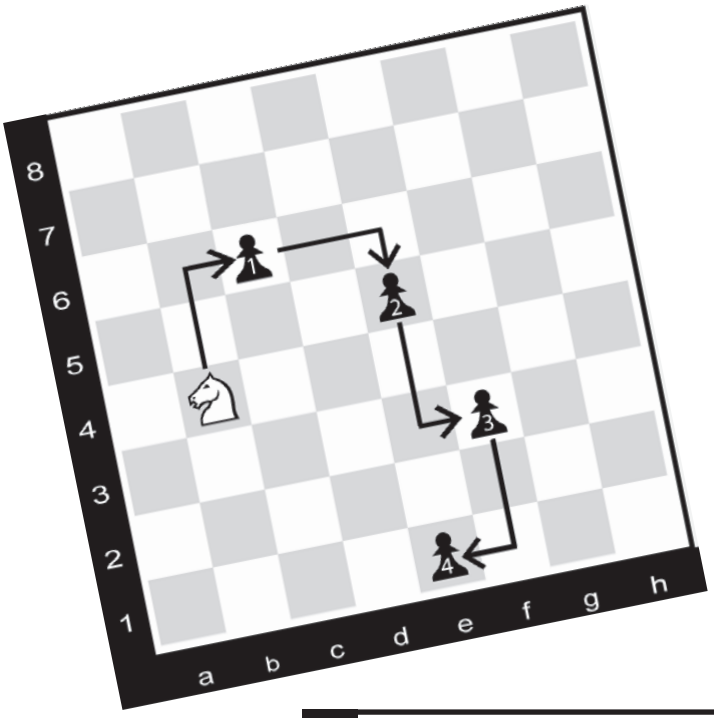

Use the knight to eliminate all the pawns on the board. A knight moves in an 'L-shape' (2 spaces in one direction, 1 space in another) in any direction. It can get rid of all four pawns by moving up two spaces and to the right one space, to the right two spaces and down one, down two spaces and right one, and, finally, down two and and to the left one space. Four pawns, four moves.
An efficient way to describe this is by writing the moves out like this:

c6 e5 f3 e1

SAMPLE PUZZLES

♘5

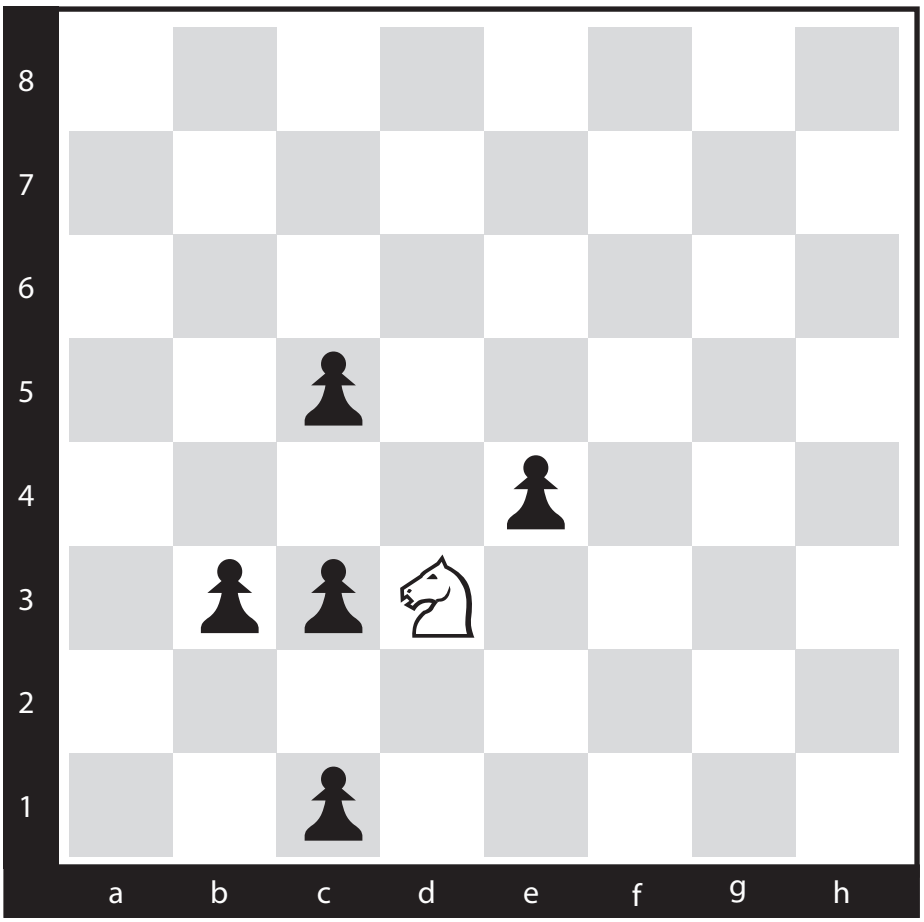

1. _____ _____ _____ _____ _____

Pawn Mower ♦ Volume 2 Samples
© 2010 Ashley Parr, LLC

5

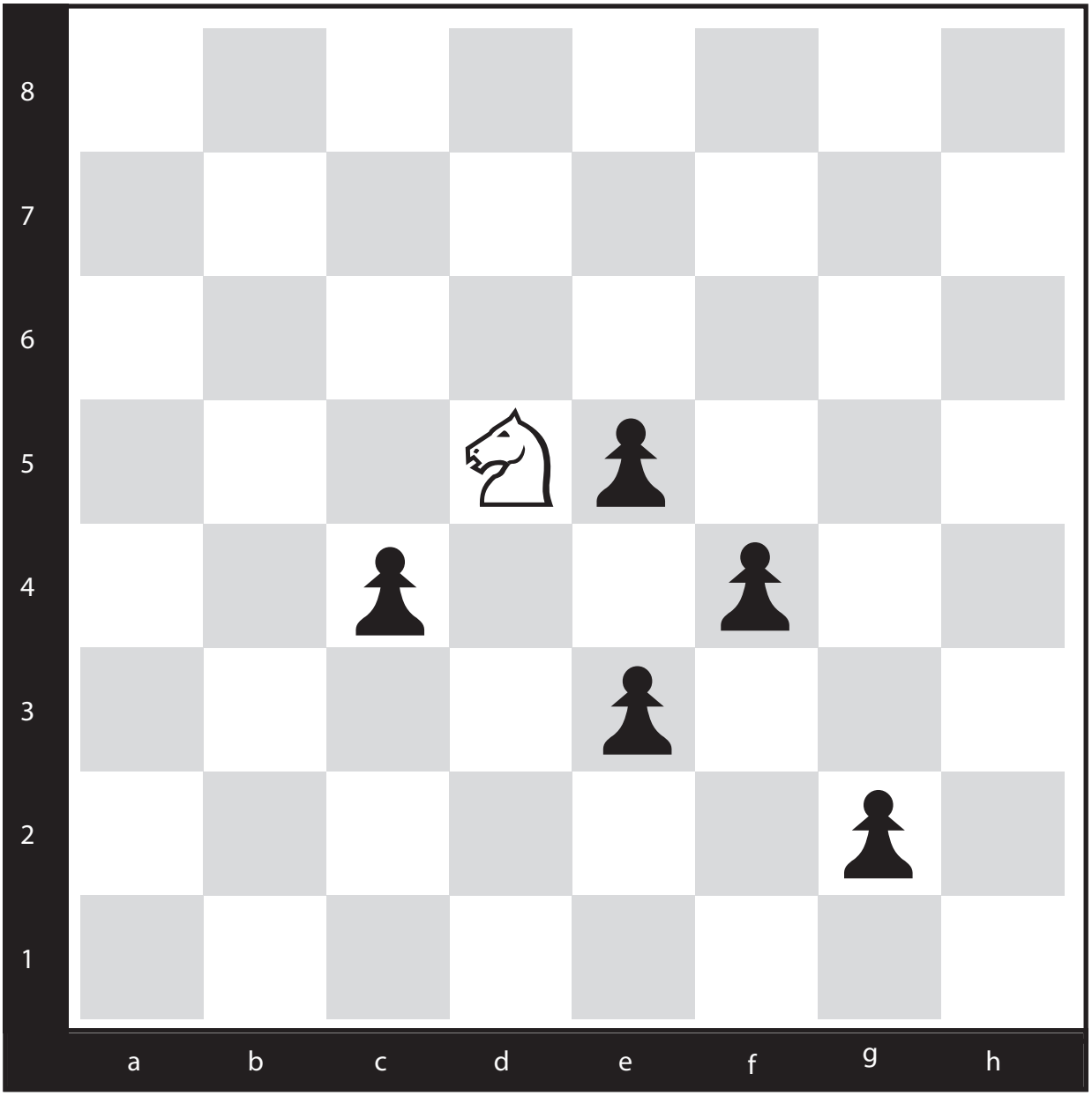

2. _____ _____ _____ _____ _____

© 2010 Ashley Parr, LLC

6

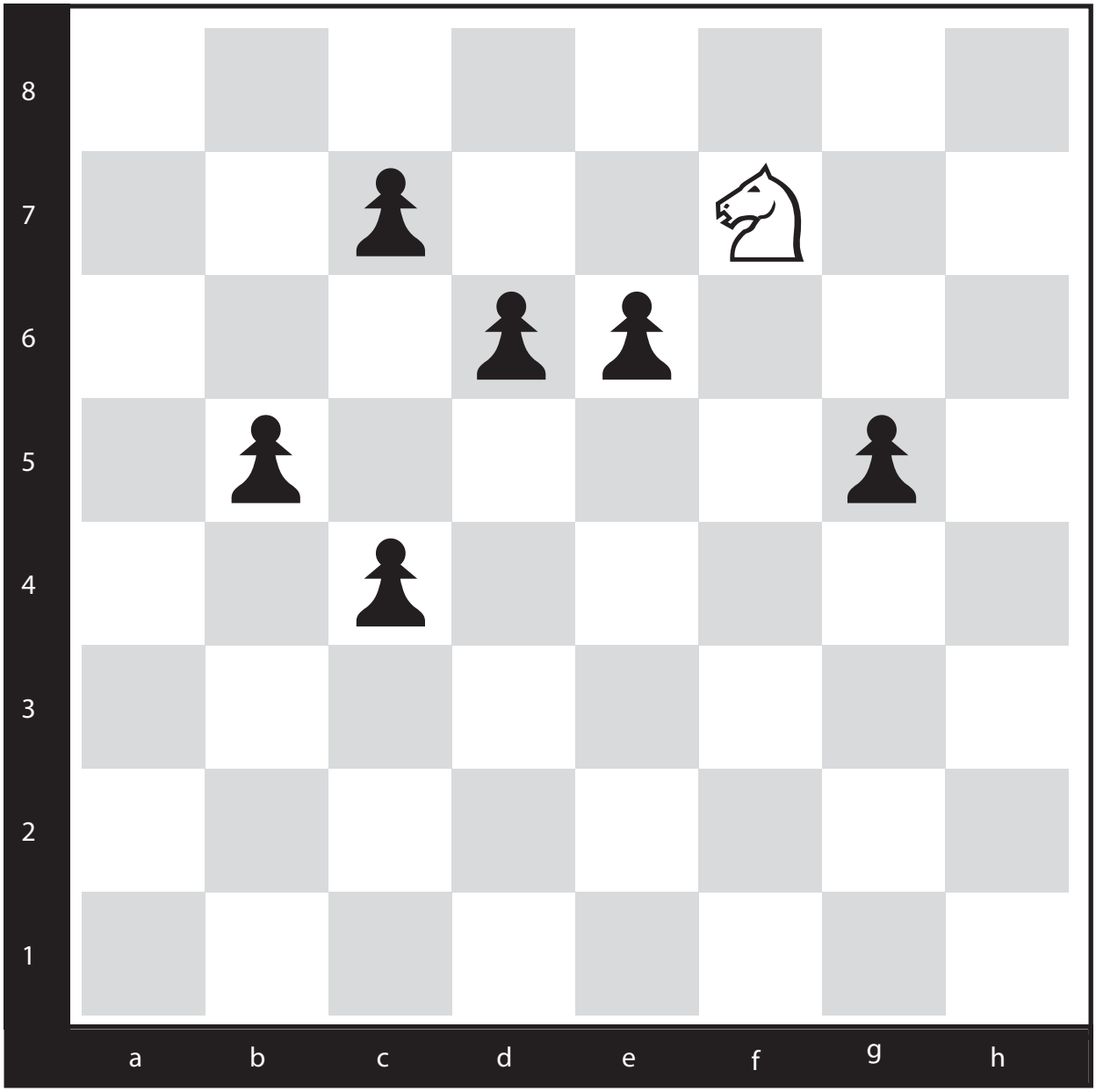

3. _____ _____ _____ _____ _____ _____

© 2010 Ashley Parr, LLC

6

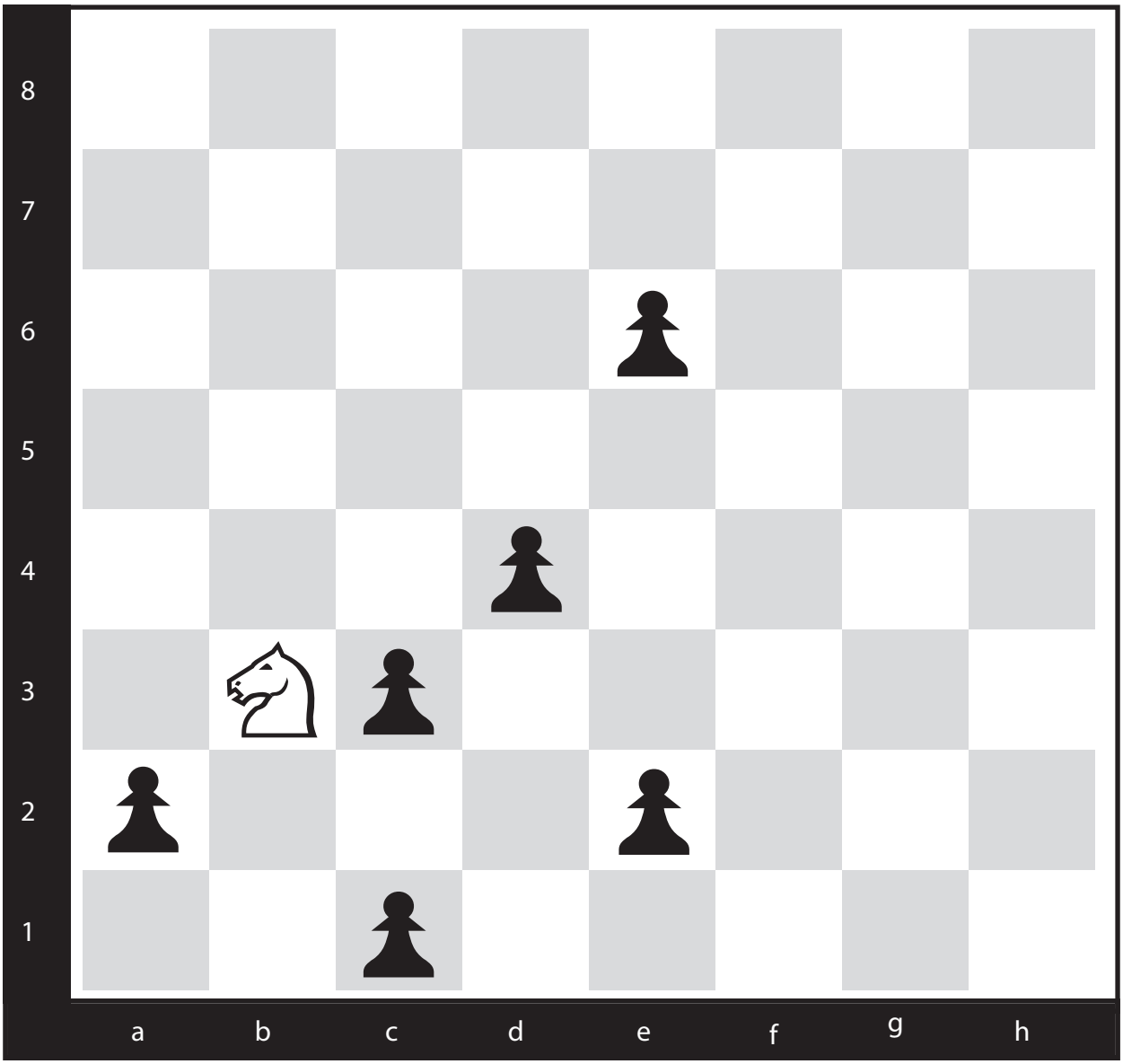

4. _____ _____ _____ _____ _____ _____

© 2010 Ashley Parr, LLC

7

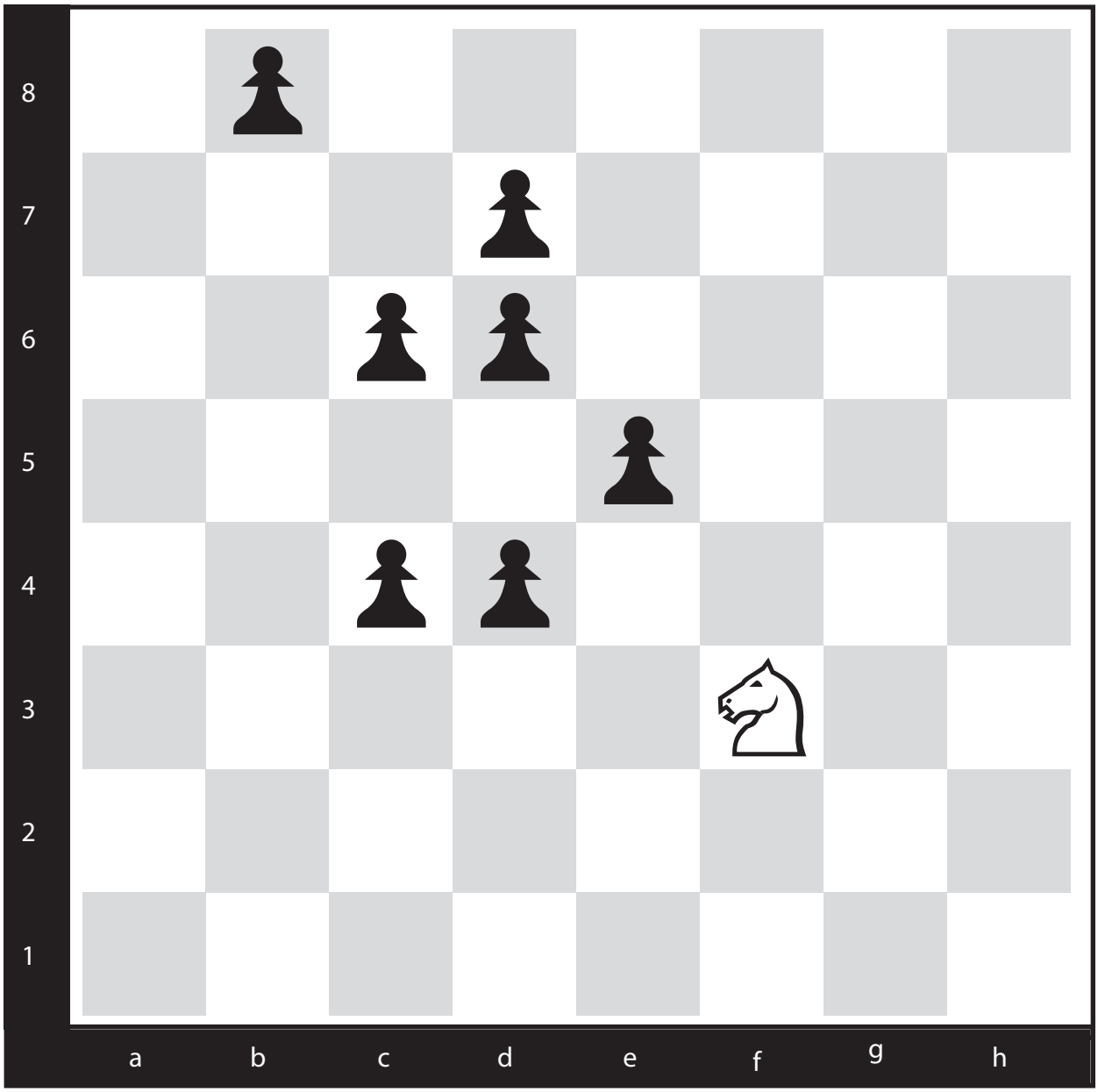

5. _____ _____ _____ _____ _____ _____

_____

© 2010 Ashley Parr, LLC

9

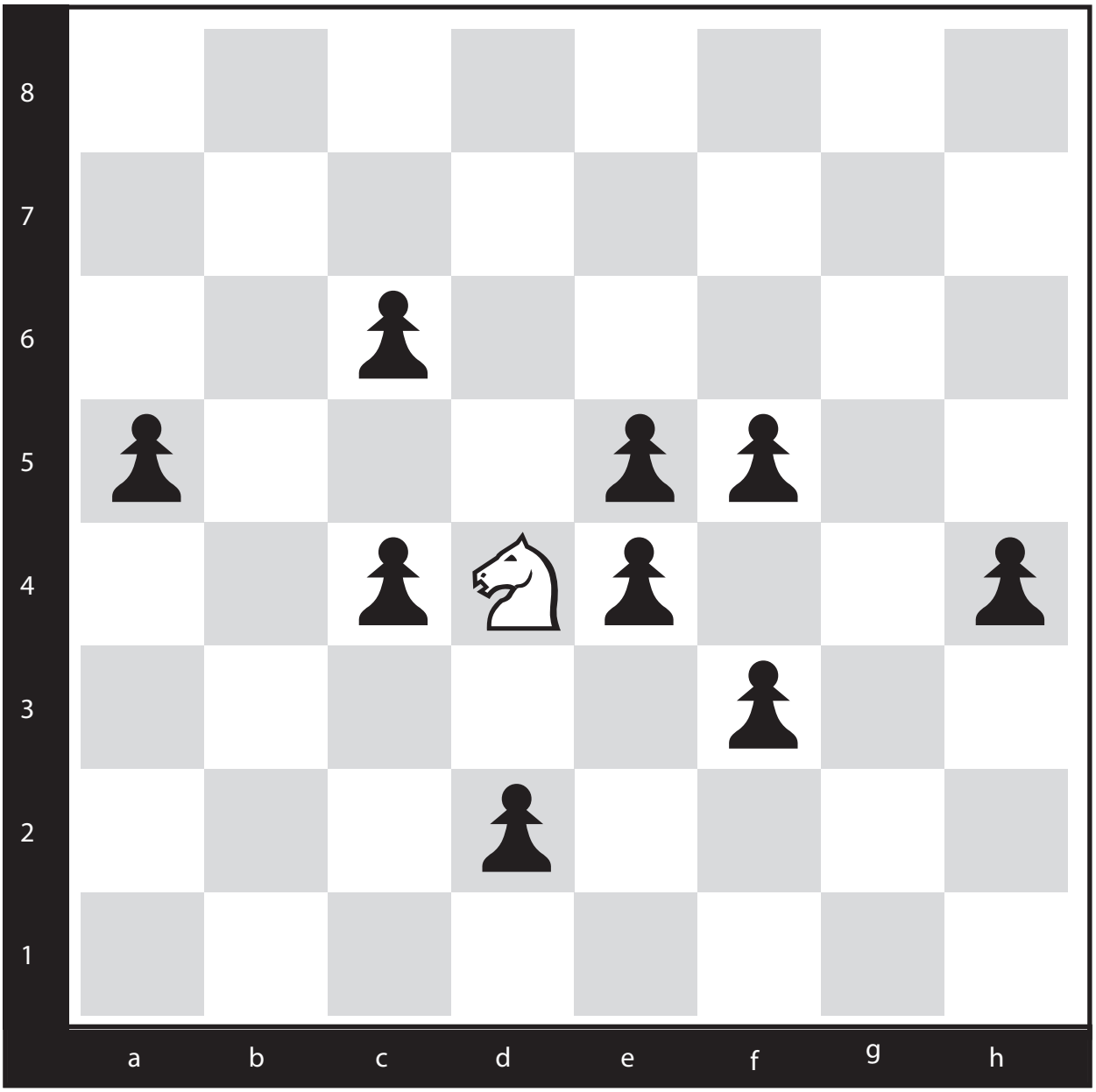

6. _____ _____ _____ _____ _____

_____ _____ _____ _____

© 2010 Ashley Parr, LLC

9

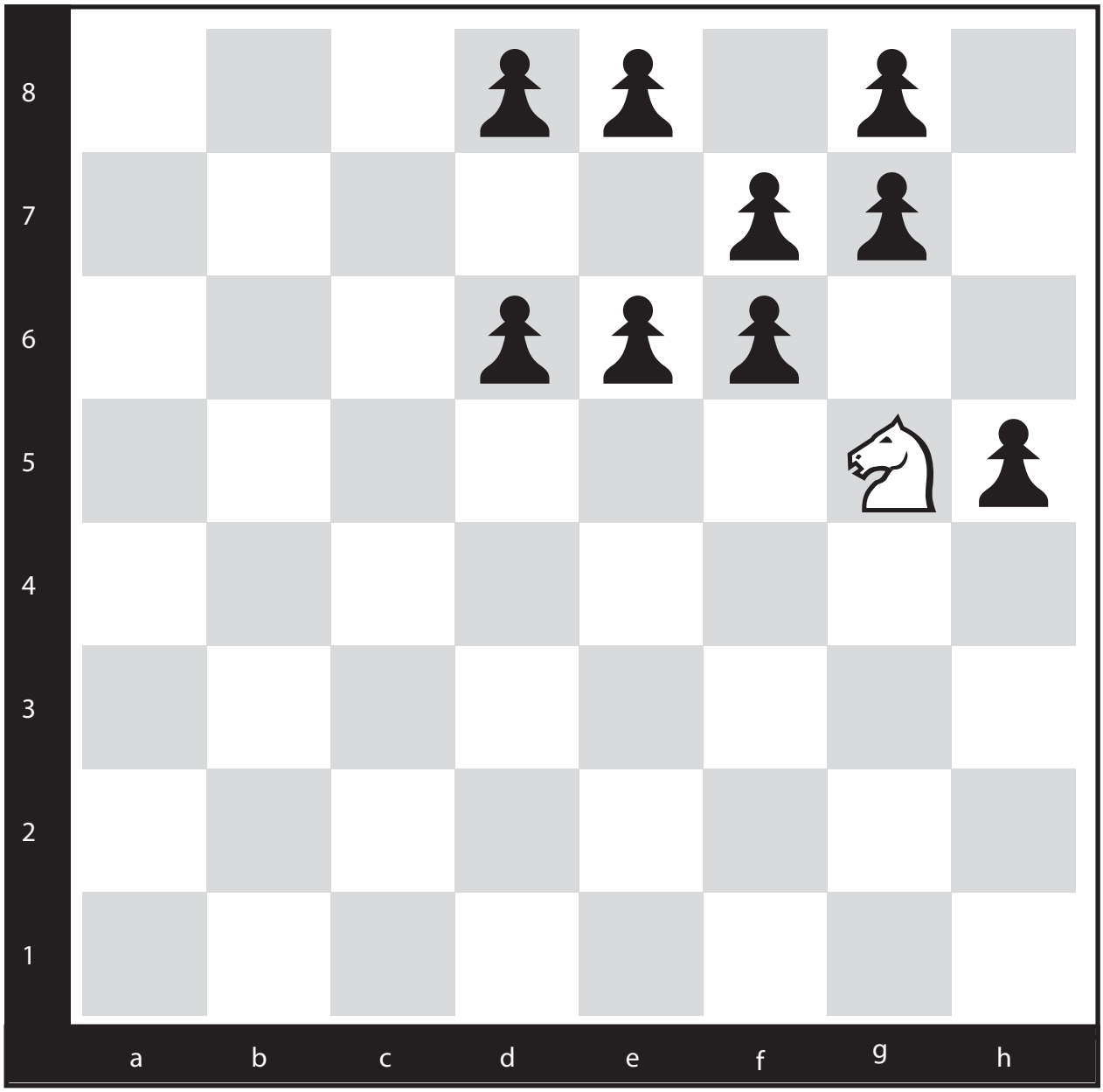

7. _____ _____ _____ _____ _____

_____ _____ _____ _____

© 2010 Ashley Parr, LLC

10

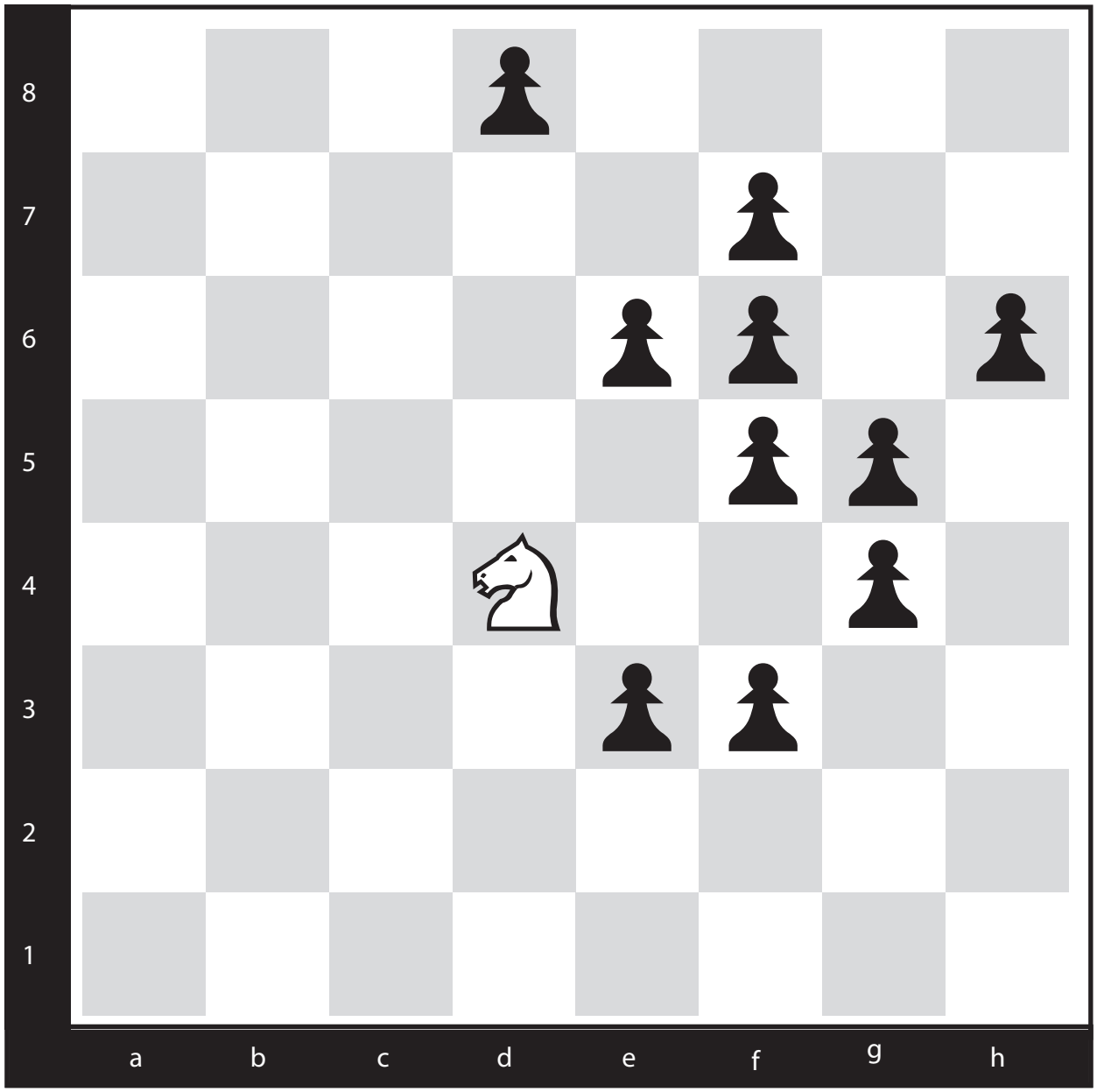

8. _____ _____ _____ _____ _____

_____ _____ _____ _____ _____

© 2010 Ashley Parr, LLC

18

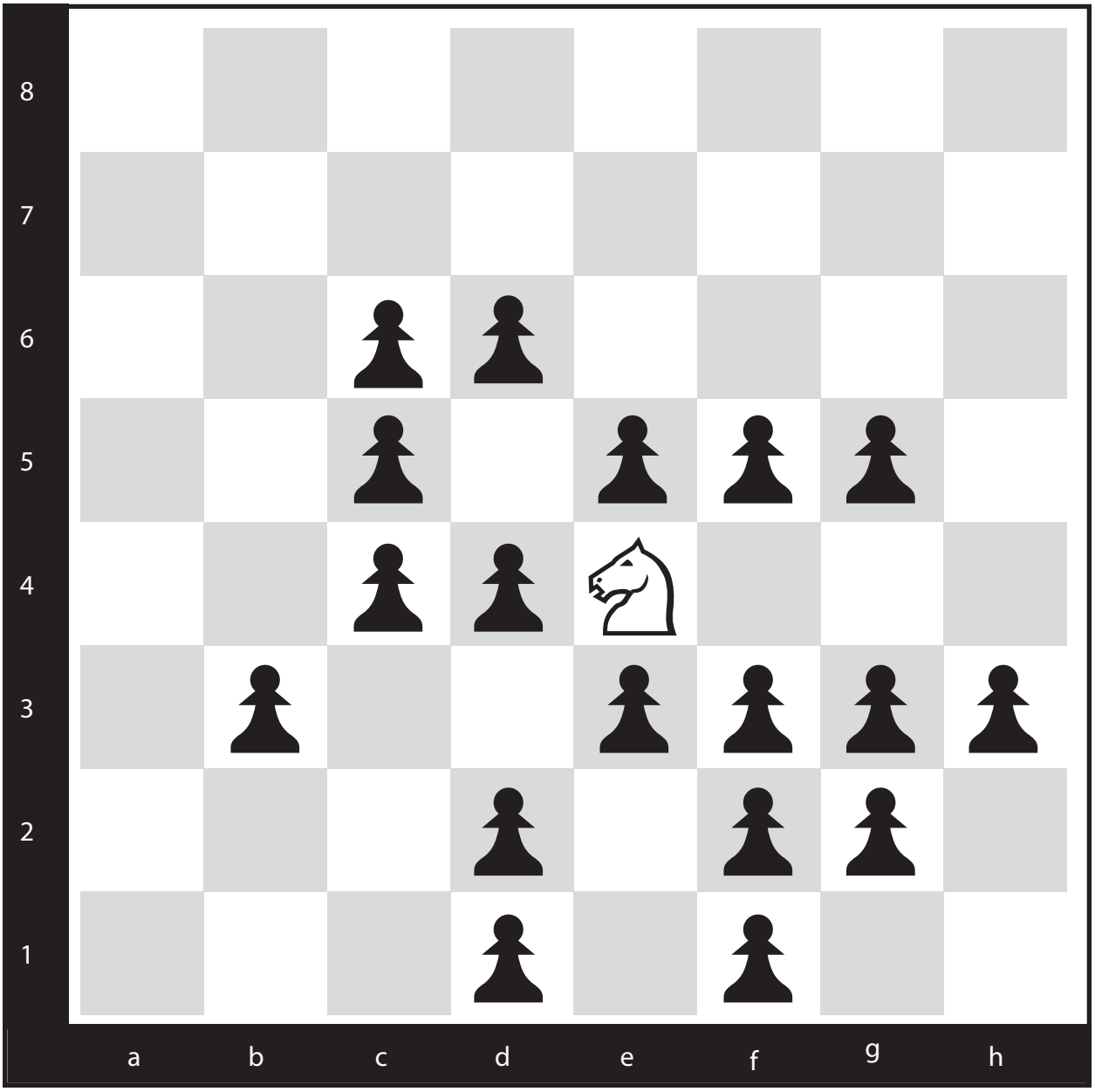

9. _____ _____ _____ _____ _____ _____

_____ _____ _____ _____ _____ _____

_____ _____ _____ _____ _____ _____

© 2010 Ashley Parr, LLC

ANSWERS FOR KNIGHT PUZZLES

1. c1, b3, c5, e4, c3
2. f4, g2, e3, c4, e5
3. g5, e6, c7, b5, d6, c4
4. c1, a2, c3, e2, d4, e6
5. d4, c6, b8, d7, e5, c4, d6
6. f5, h4, f3, e5, c6, a5, c4, d2, e4
7. e6, d8, f7, d6, e8, g7, h5, f6, g8
8. f3, g5, e6, d8, f7, h6, f5, e3, g4, f6
9. c5, b3, d4, c6, e5, c4, d6, f5, g3, f1, d2, f3, g5, h3, f2, d1, e3, g2

© 2010 Ashley Parr, LLC

ROOK PUZZLES
BISHOP PUZZLES
KNIGHT PUZZLES
ANSWERS

PAWN MOWER

QUEEN INSTRUCTIONS

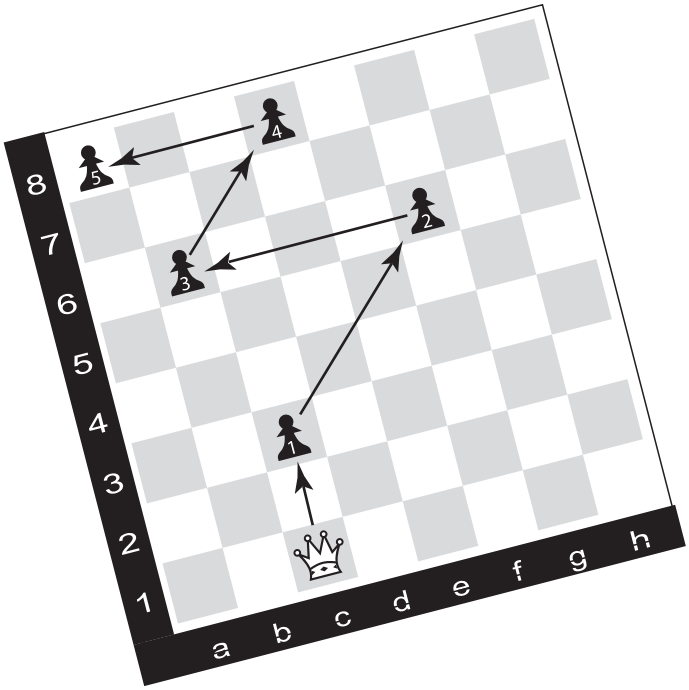

Use the queen to eliminate all the pawns on the board. A queen moves horizontally, vertically, and diagonally, in any direction. It can get rid of all five pawns by moving up, then diagonally up and right, then left, then diagonally up and right, and finally, left. Five pawns, five moves. An efficient way to describe this is by writing the moves out like this: c3 f6 b6 d8 a8

SAMPLE PUZZLES

♕5

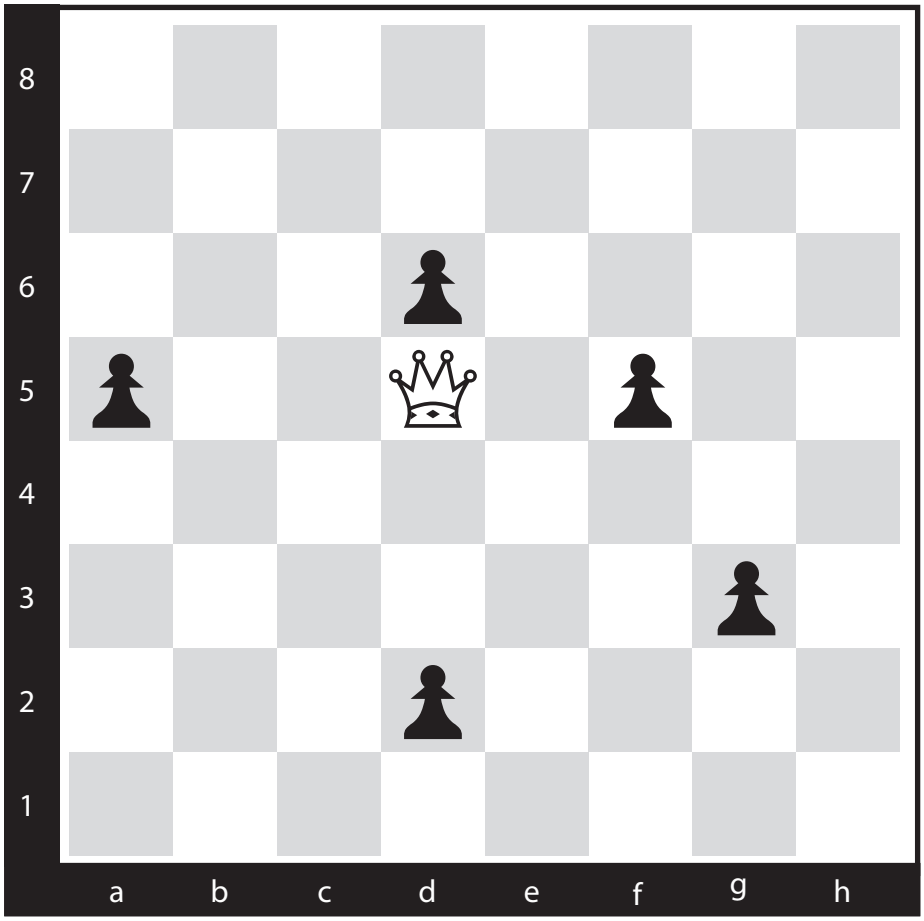

1. _____ _____ _____ _____ _____

Pawn Mower ♦ Volume 2 Samples
© 2010 Ashley Parr, LLC

♕5

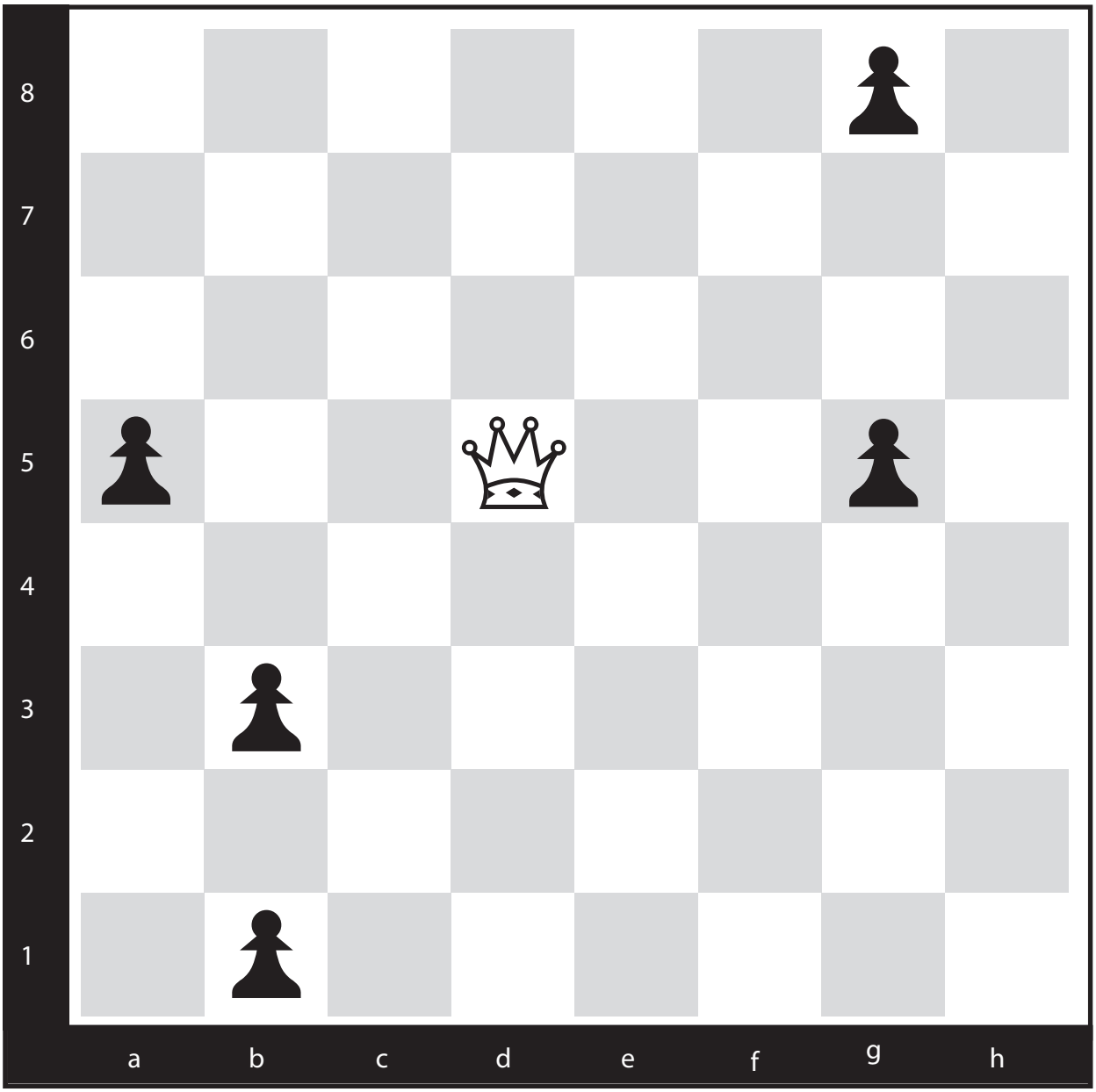

2. _____ _____ _____ _____ _____

© 2010 Ashley Parr, LLC

♕6

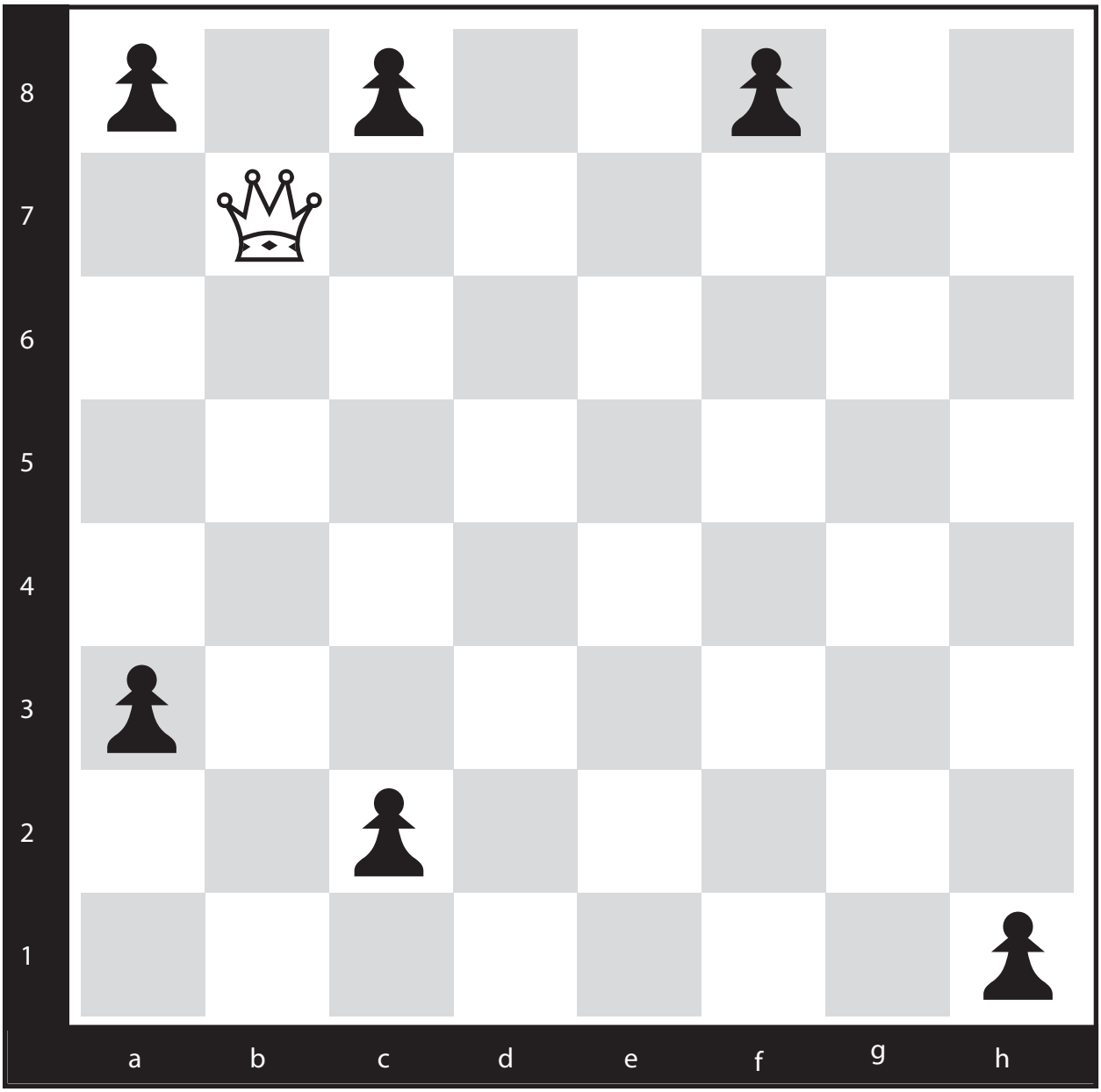

3. _____ _____ _____ _____ _____ _____

© 2010 Ashley Parr, LLC

6

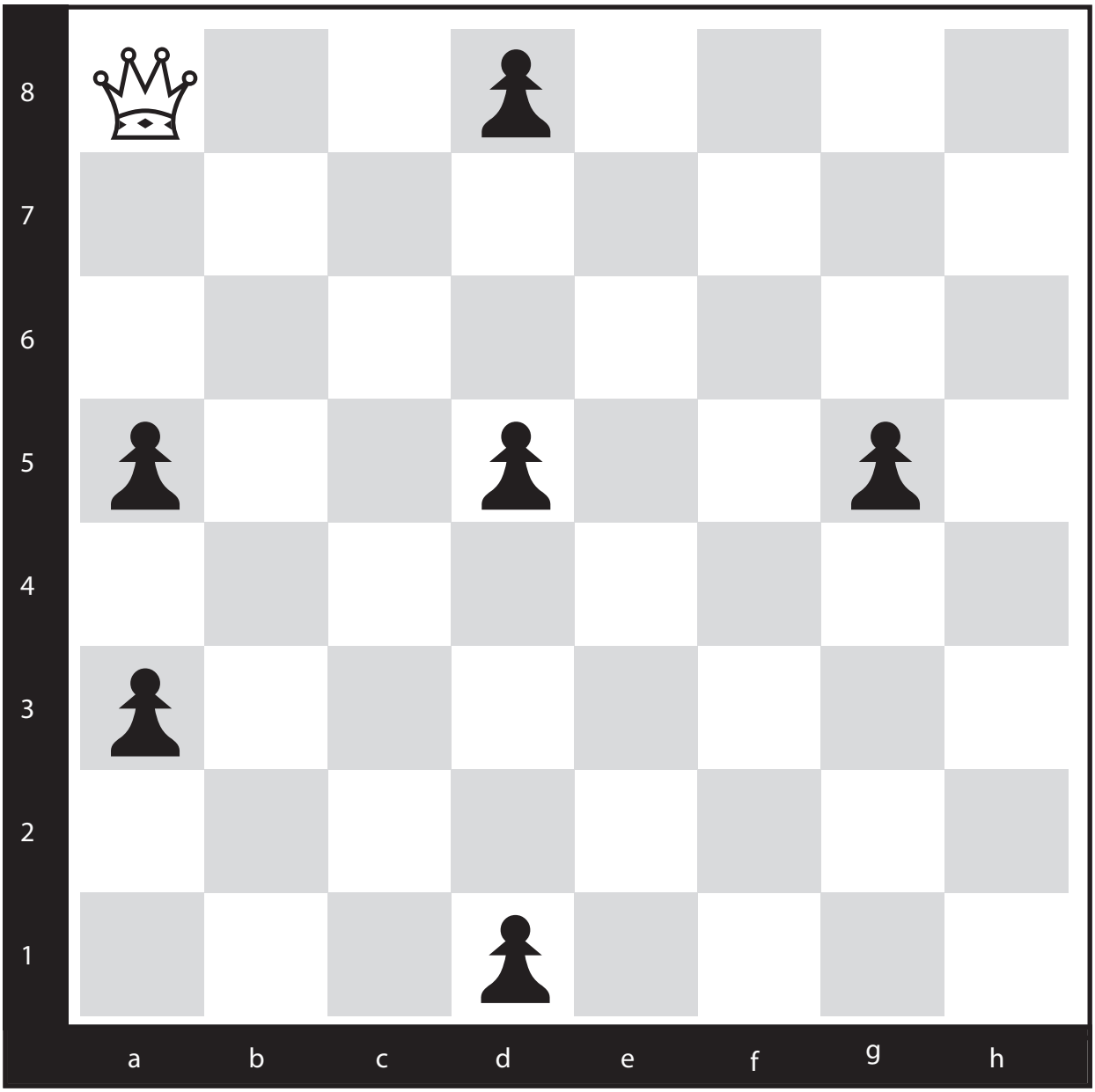

4. _____ _____ _____ _____ _____ _____

© 2010 Ashley Parr, LLC

7

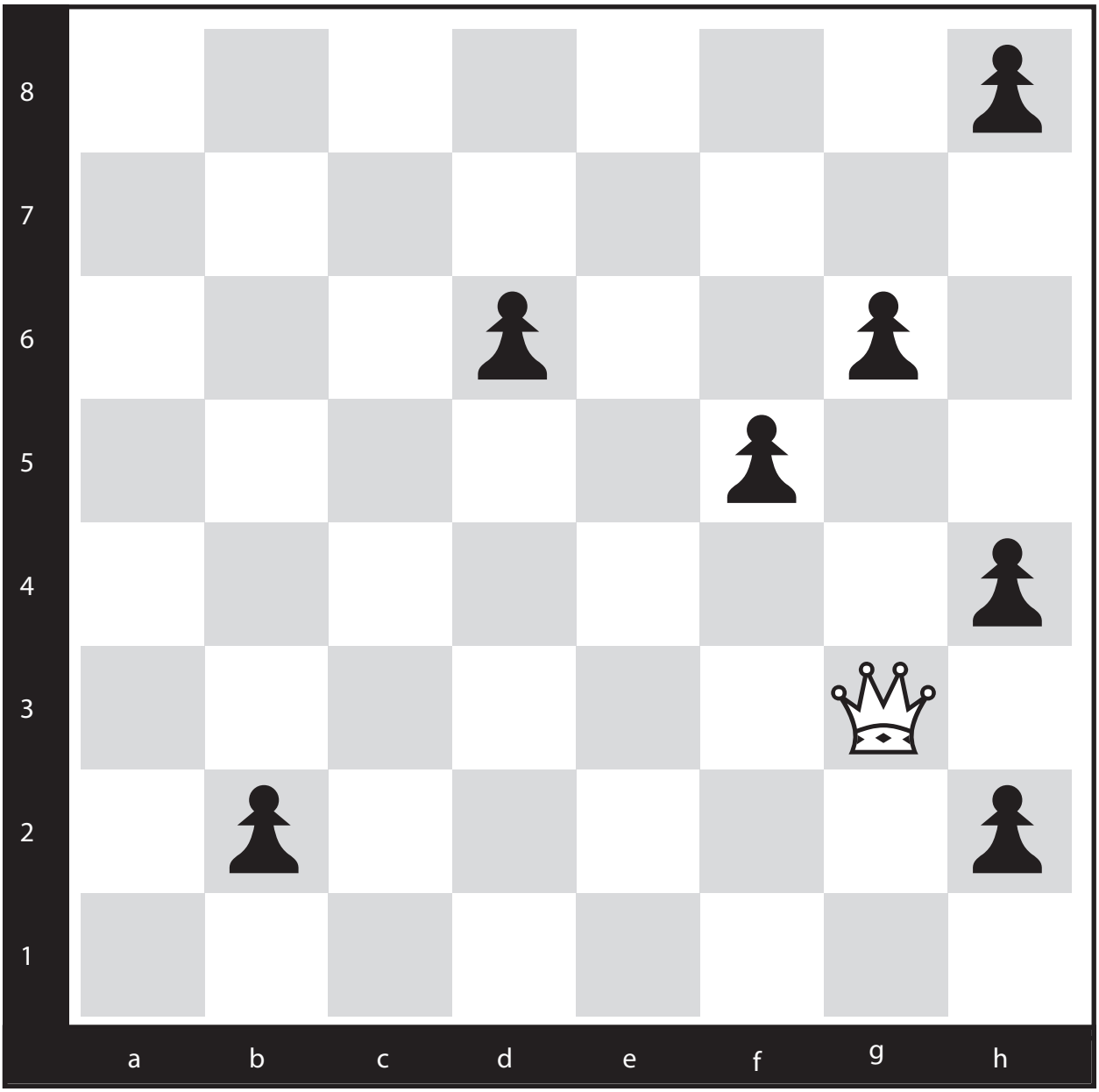

5. _____ _____ _____ _____ _____ _____

_____

© 2010 Ashley Parr, LLC

9

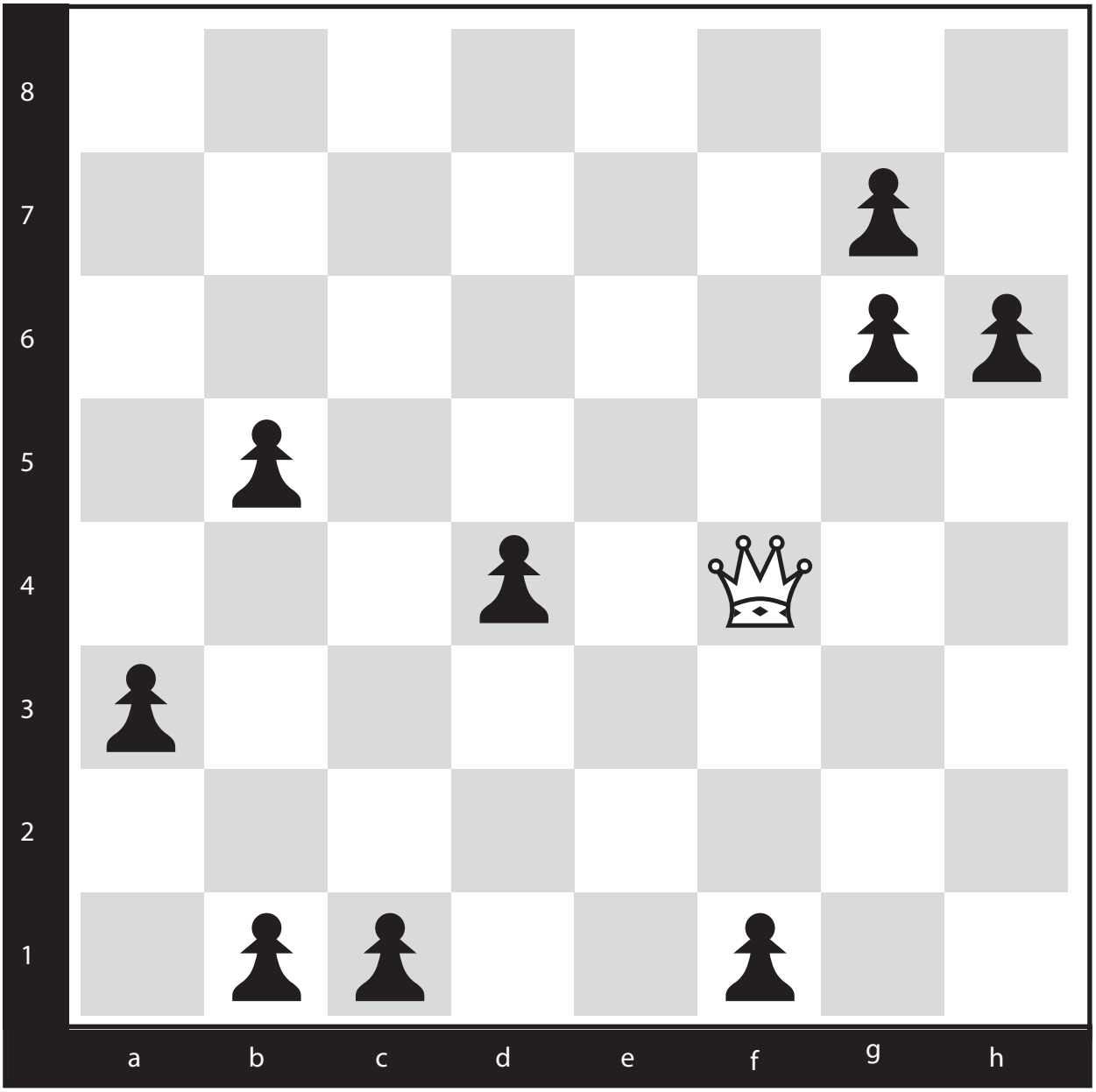

6. _____ _____ _____ _____ _____

_____ _____ _____ _____

© 2010 Ashley Parr, LLC

9

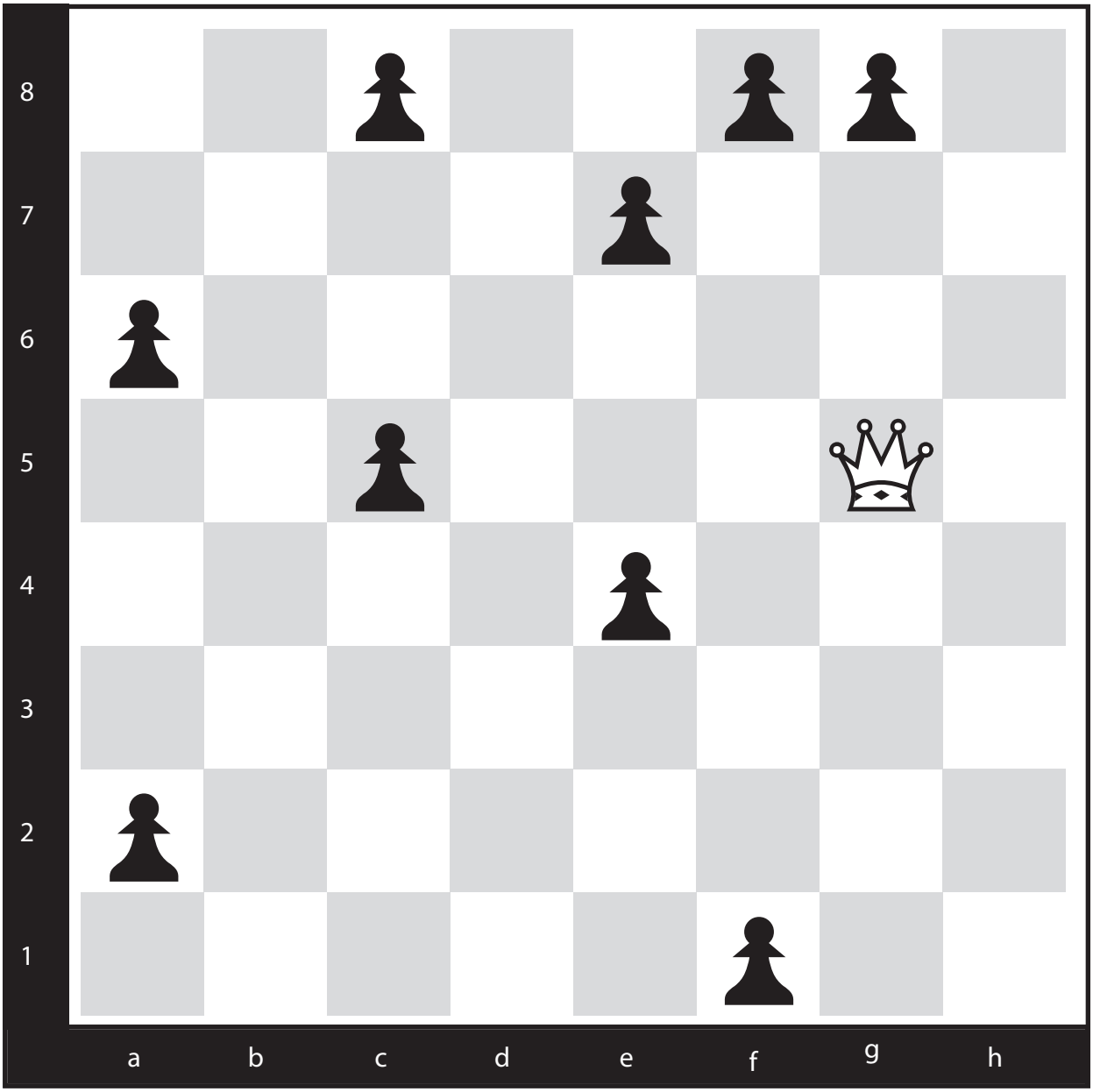

7. _____ _____ _____ _____ _____

_____ _____ _____ _____

© 2010 Ashley Parr, LLC

10

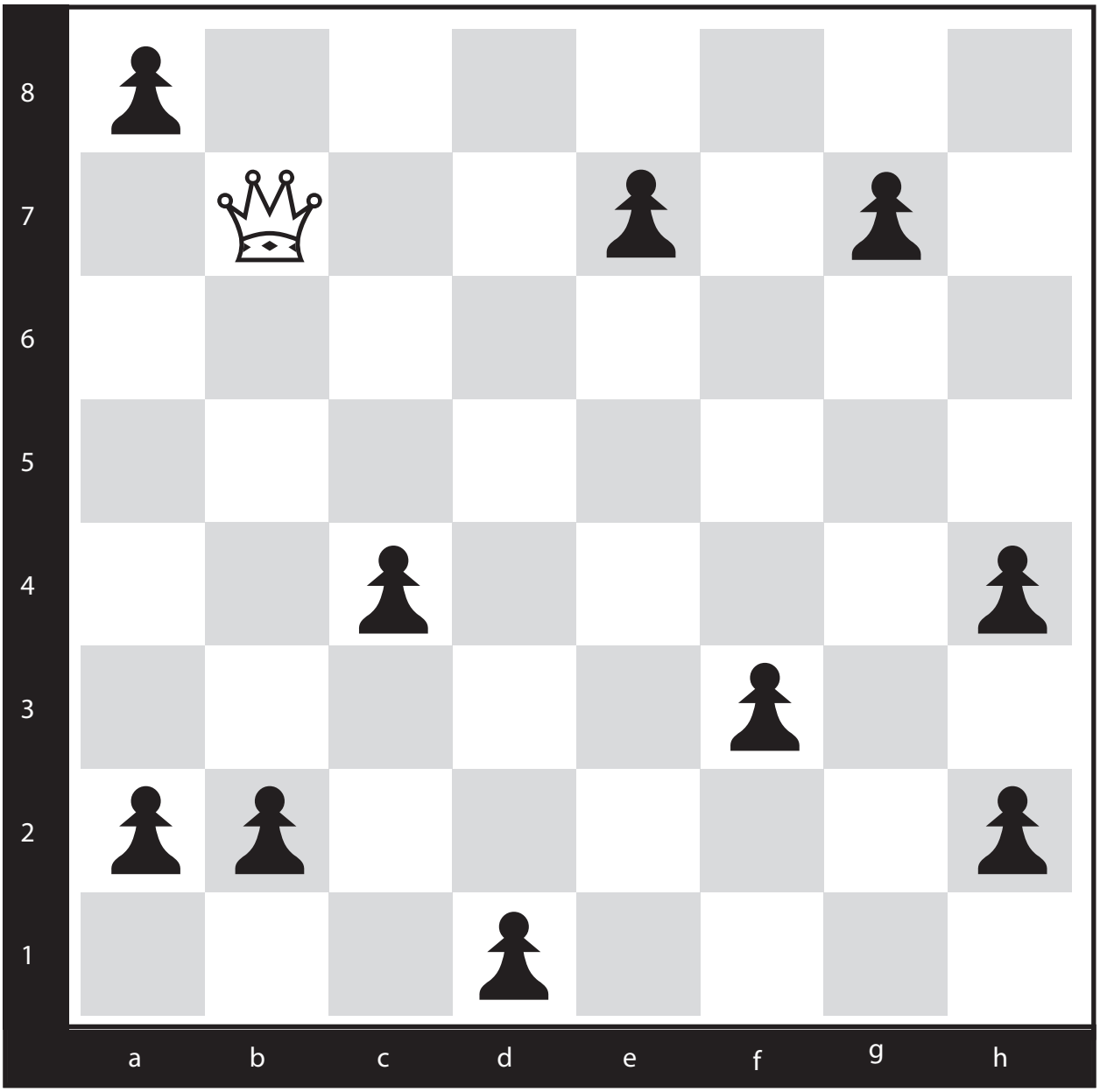

8. _____ _____ _____ _____ _____

_____ _____ _____ _____ _____

© 2010 Ashley Parr, LLC

11

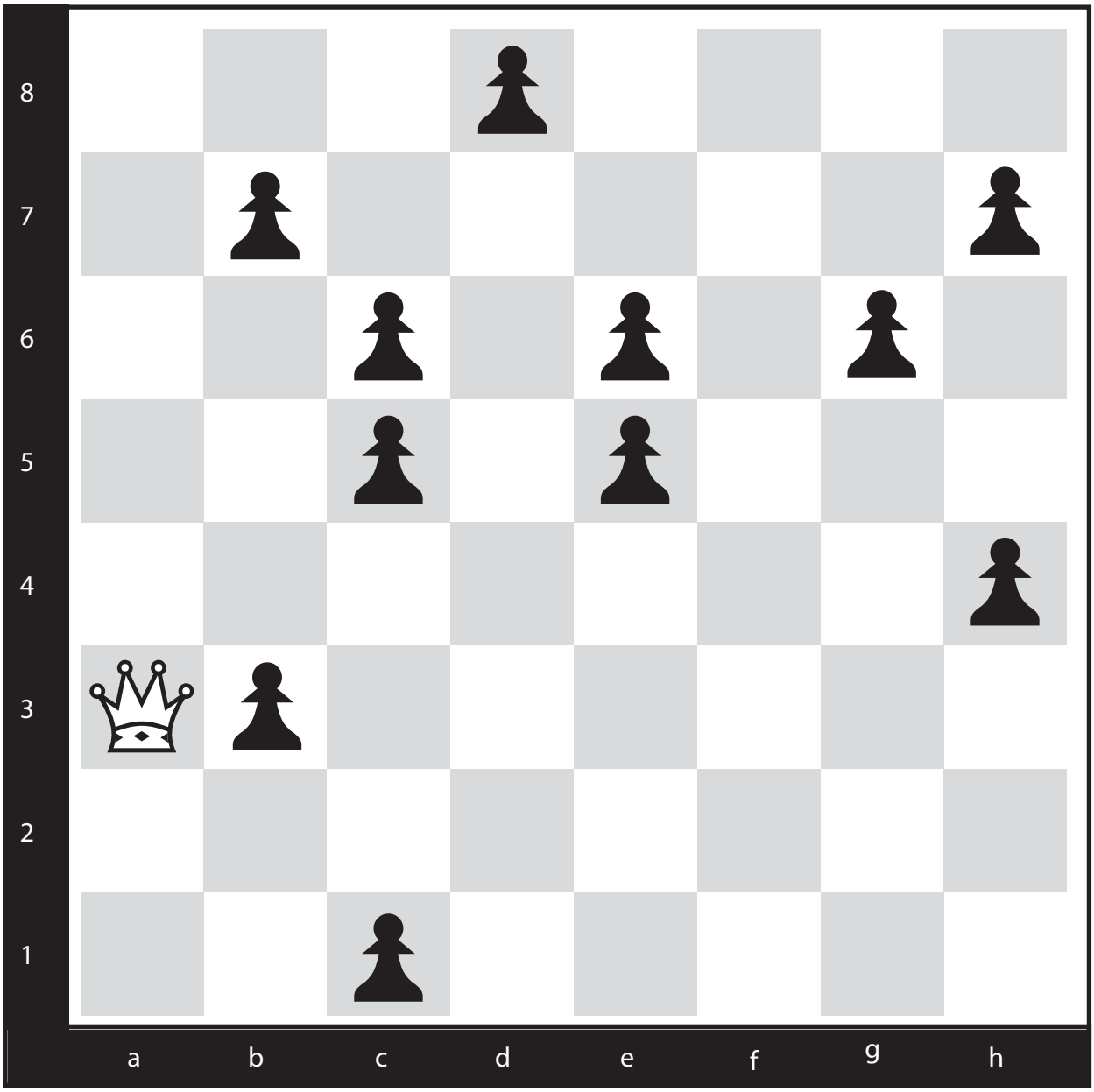

9. _____ _____ _____ _____ _____ _____

_____ _____ _____ _____ _____

© 2010 Ashley Parr, LLC

ANSWERS FOR QUEEN PUZZLES

1. f5, a5, d2, d6, g3
2. a5, g5, g8, b3, b1
3. h1, a8, a3, f8, c8, c2
4. d5, d1, d8, g5, a5, a3
5. h4, h8, b2, h2, d6, g6, f5
6. d4, g7, h6, g6, b1, b5, f1, c1, a3
7. g8, a2, a6, f1, f8, c8, c5, e7, e4
8. e7, g7, b2, h2, h4, c4, a2, a8, f3, d1
9. c1, c5, e5, e6, b3, b7, c6, g6, h7, h4, d8

© 2010 Ashley Parr, LLC